First Step Series
www.bookline.pk

Book Title: Math 5+

Topic: Number Bond

Worksheet # 1

scan QR code for more worksheets

Student Name:_____ Date:_____

Write the missing number.

8

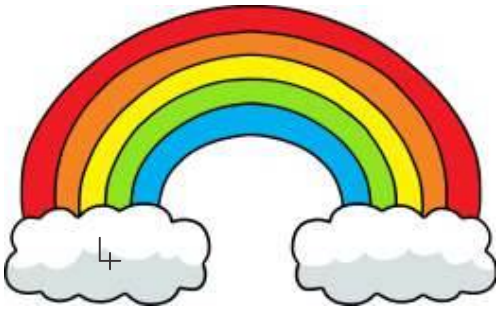

8

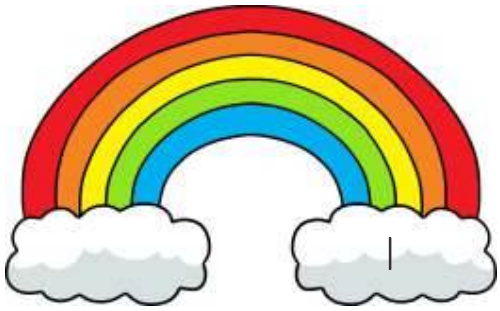

8

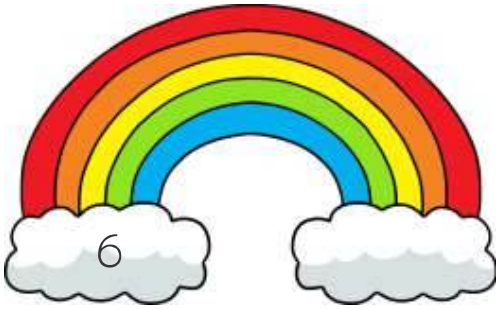

8

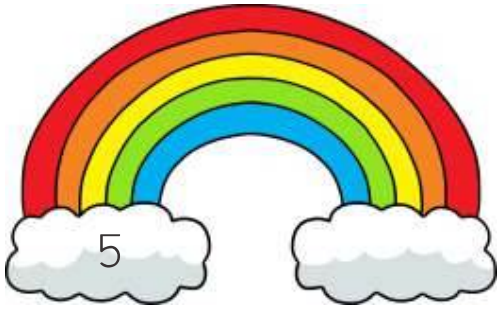

8

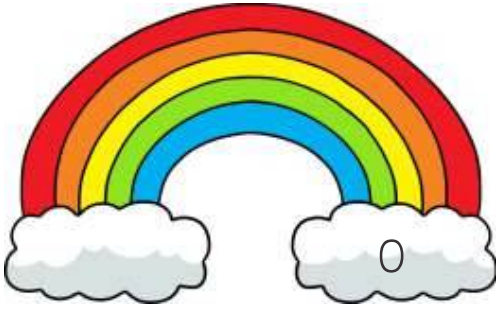

8

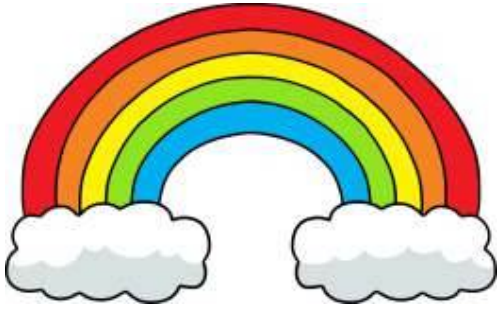

First Step Series
www.bookline.pk

Book Title: Math 5+

Topic: Number Bond

Worksheet # 2

scan QR code for more worksheets

Student Name:_____ Date:_____

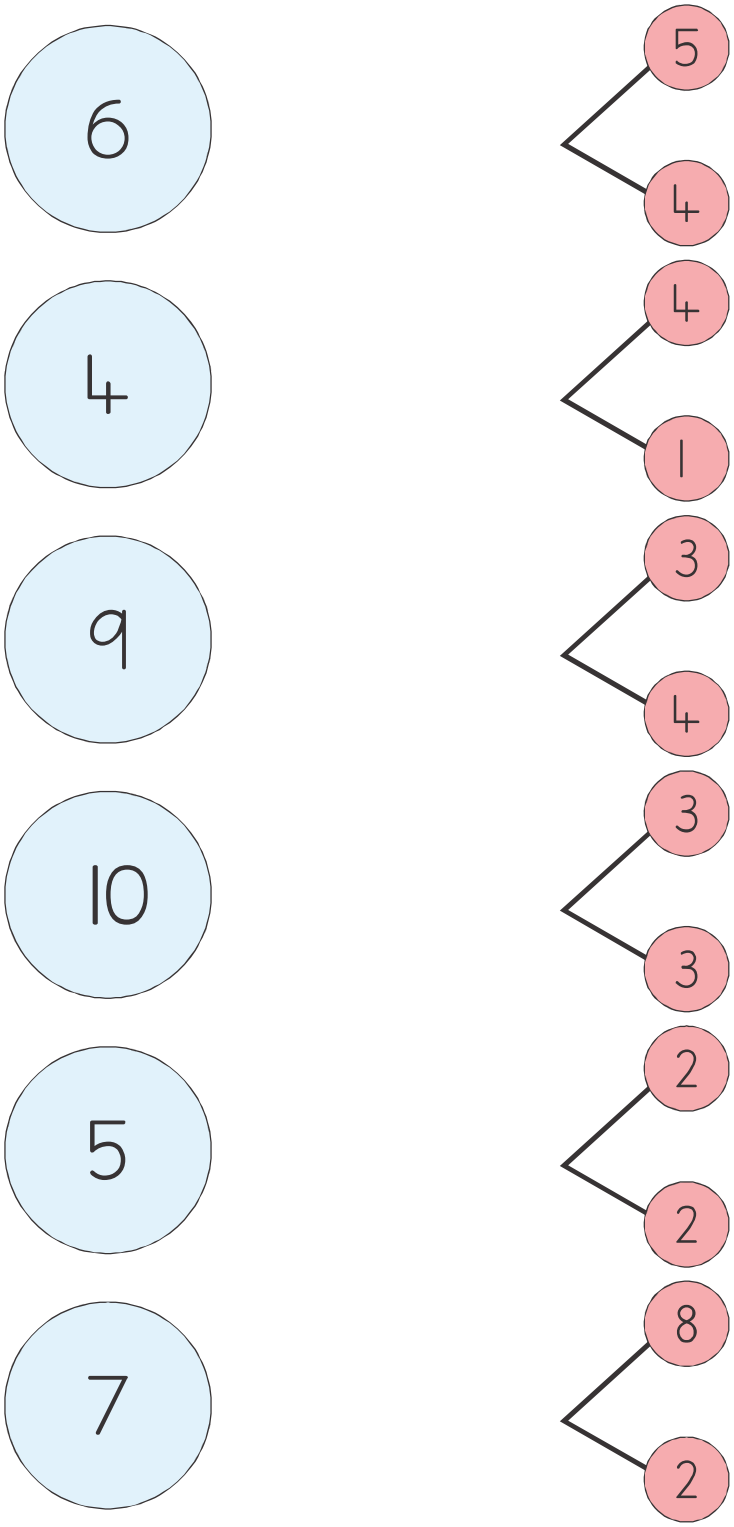

Match the numbers with their bonds.

First Step Series
www.bookline.pk

Book Title: Math 5+

Topic: Number Bond

Worksheet # 3

scan QR code for more worksheets

Student Name:_____ Date:_____

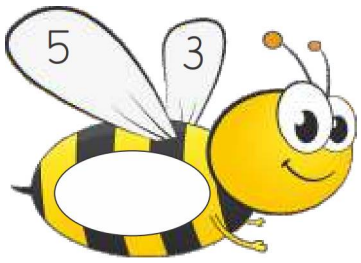

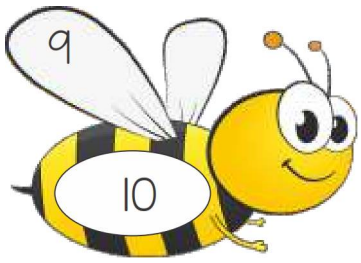

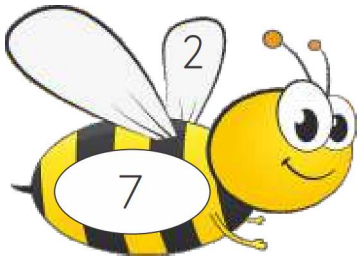

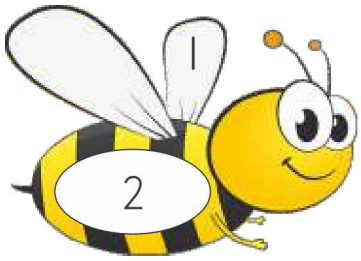

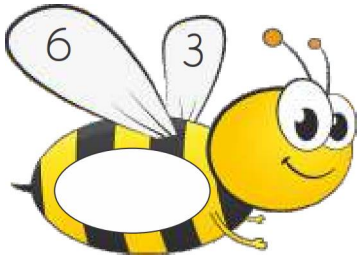

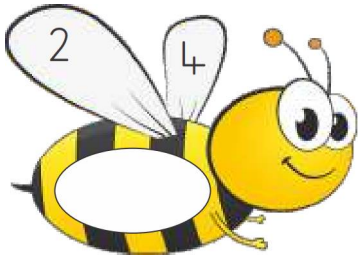

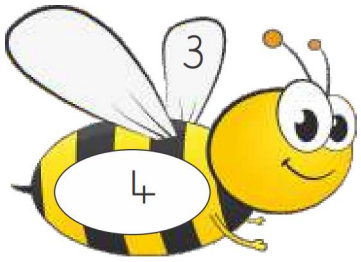

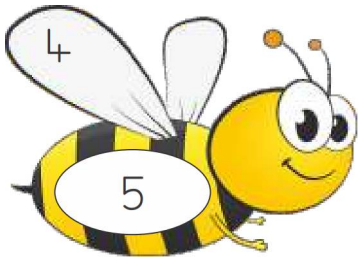

Fill in the missing number in each number bond.

First Step Series
www.bookline.pk

Book Title: Math 5+

Topic: Number Bond

Worksheet # 4

scan QR code for more worksheets

Student Name:_____ Date:_____

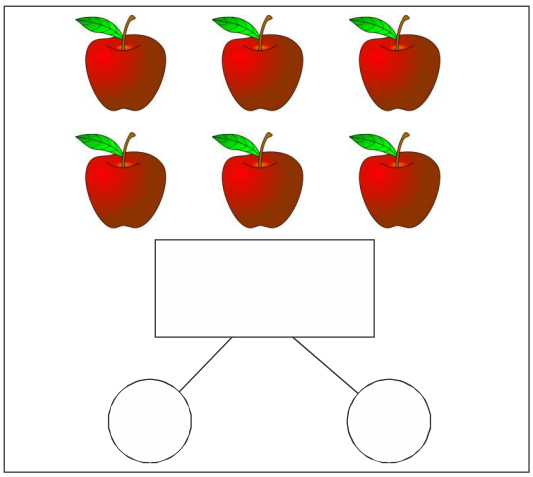

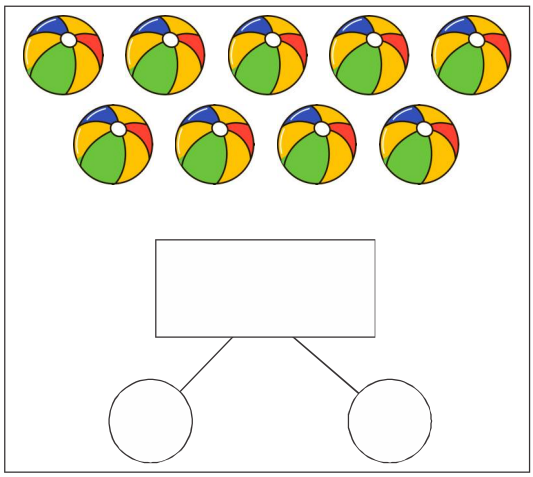

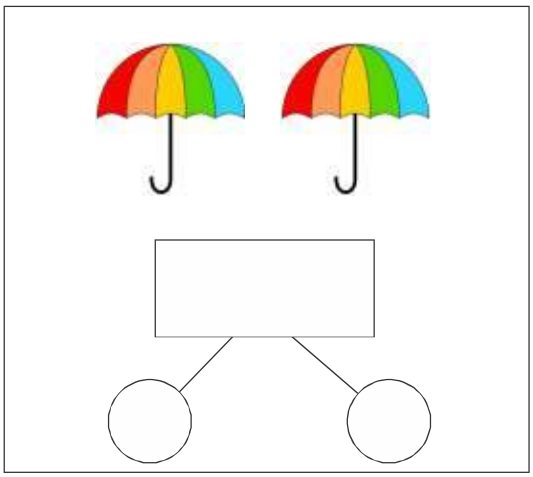

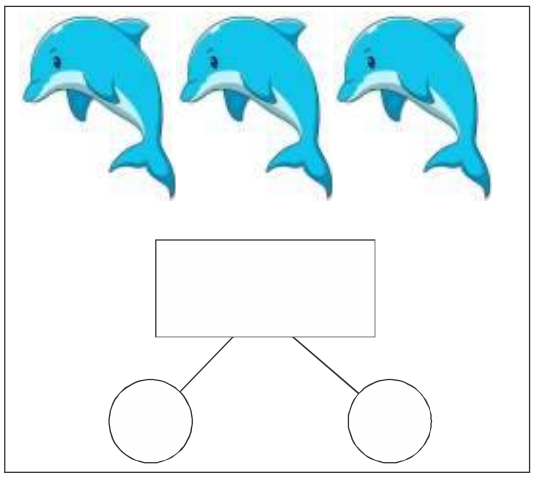

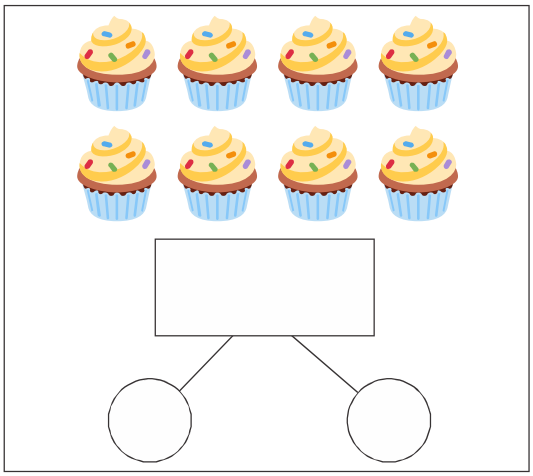

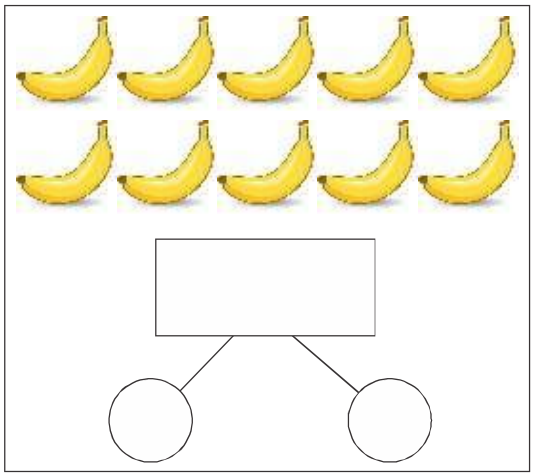

Count and write the number bonds.