First Step Series
www.bookline.pk

Book Title: Math 5+

Topic: Even and odd number

Worksheet # 1

scan QR code for more worksheets

Student Name:_____Date:_____

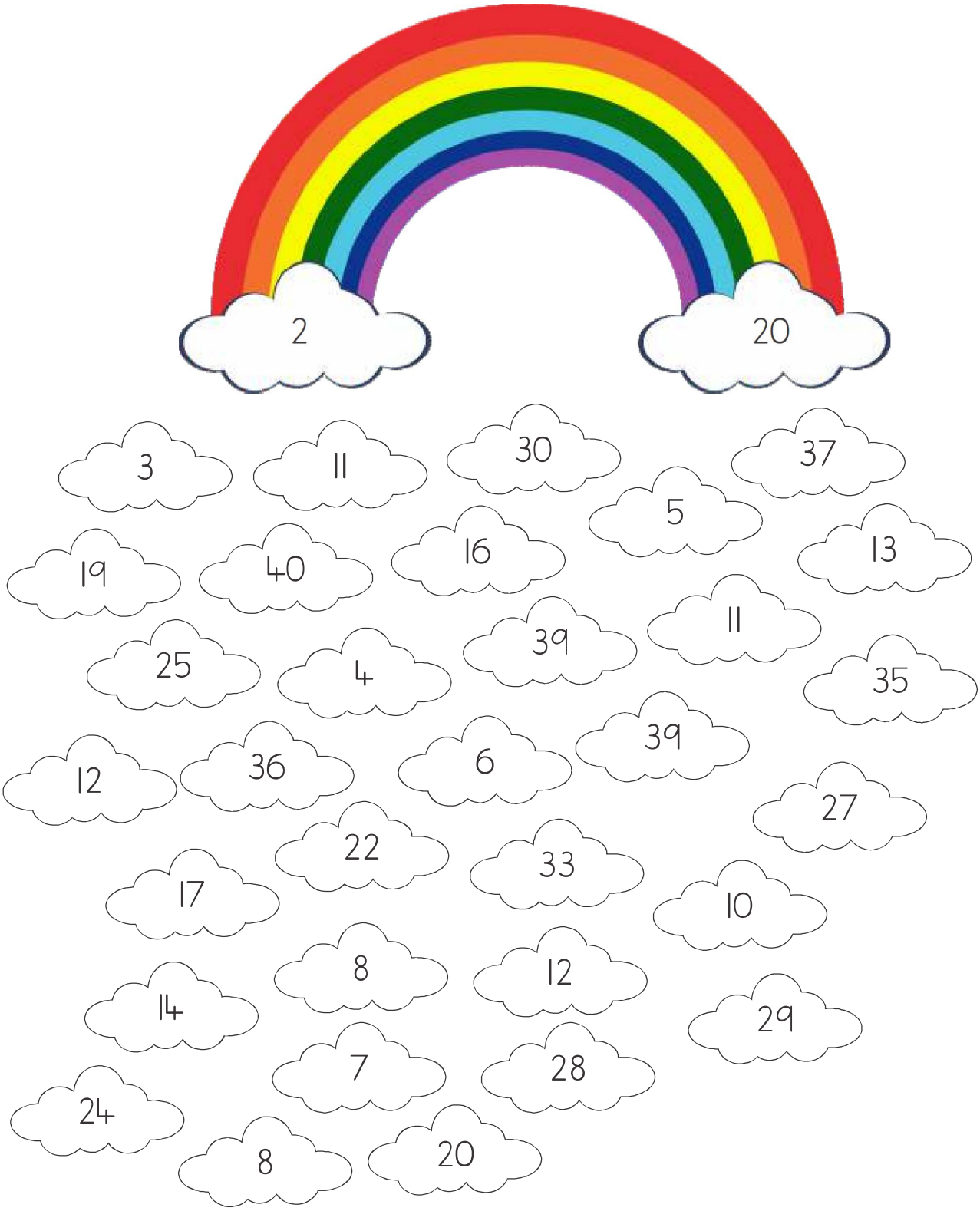

Colour the clouds which have even numbers.

First Step Series
www.bookline.pk

Book Title: Math 5+

Topic: Even and Odd

Worksheet # 2

scan QR code for more worksheets

Student Name:_____ Date:_____

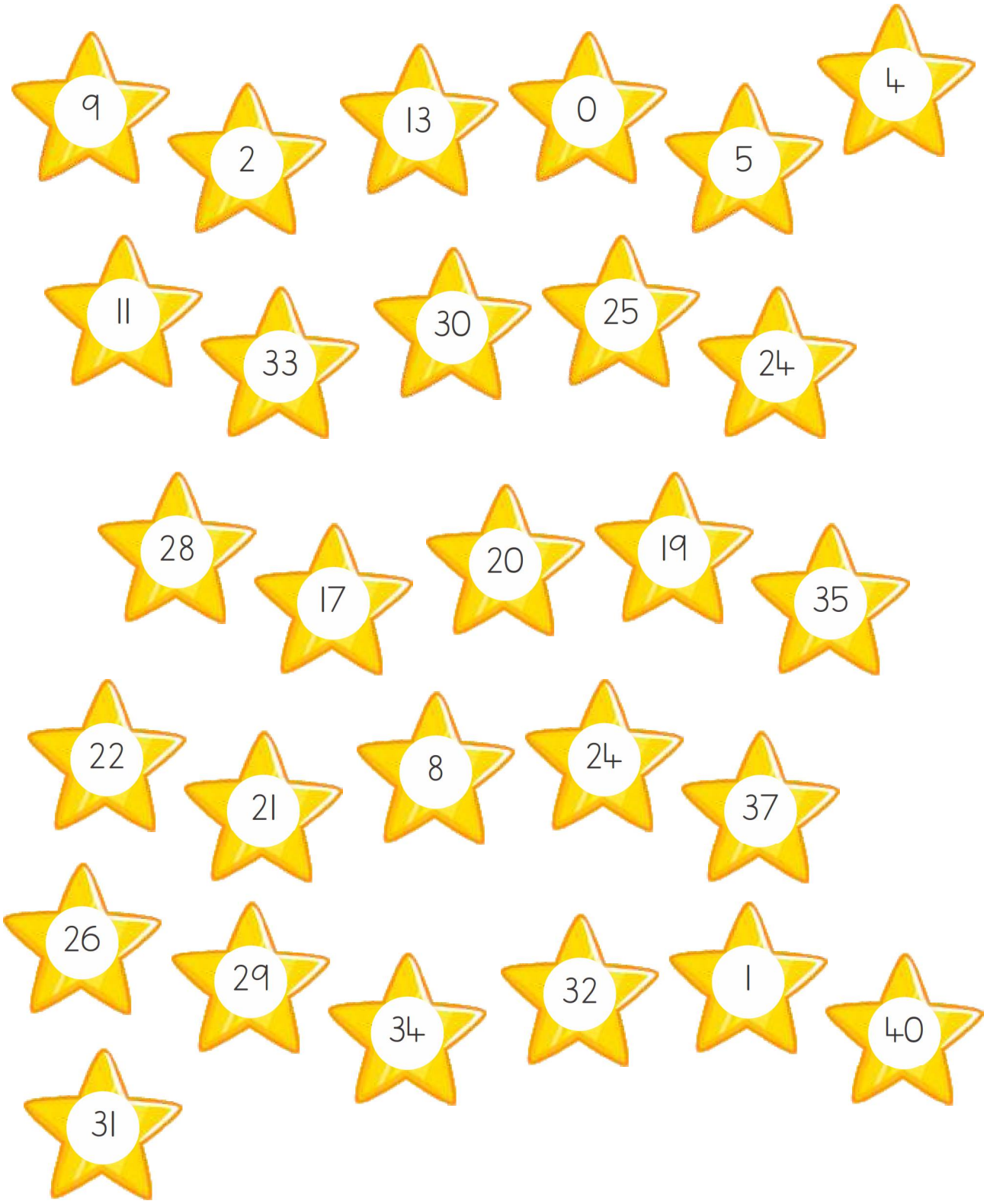

Circle the stars which have odd numbers.

First Step Series
www.bookline.pk

Book Title: Math 5+

Topic: Even and Odd

Worksheet # 3

scan QR code for more worksheets

Student Name:_____ Date:_____

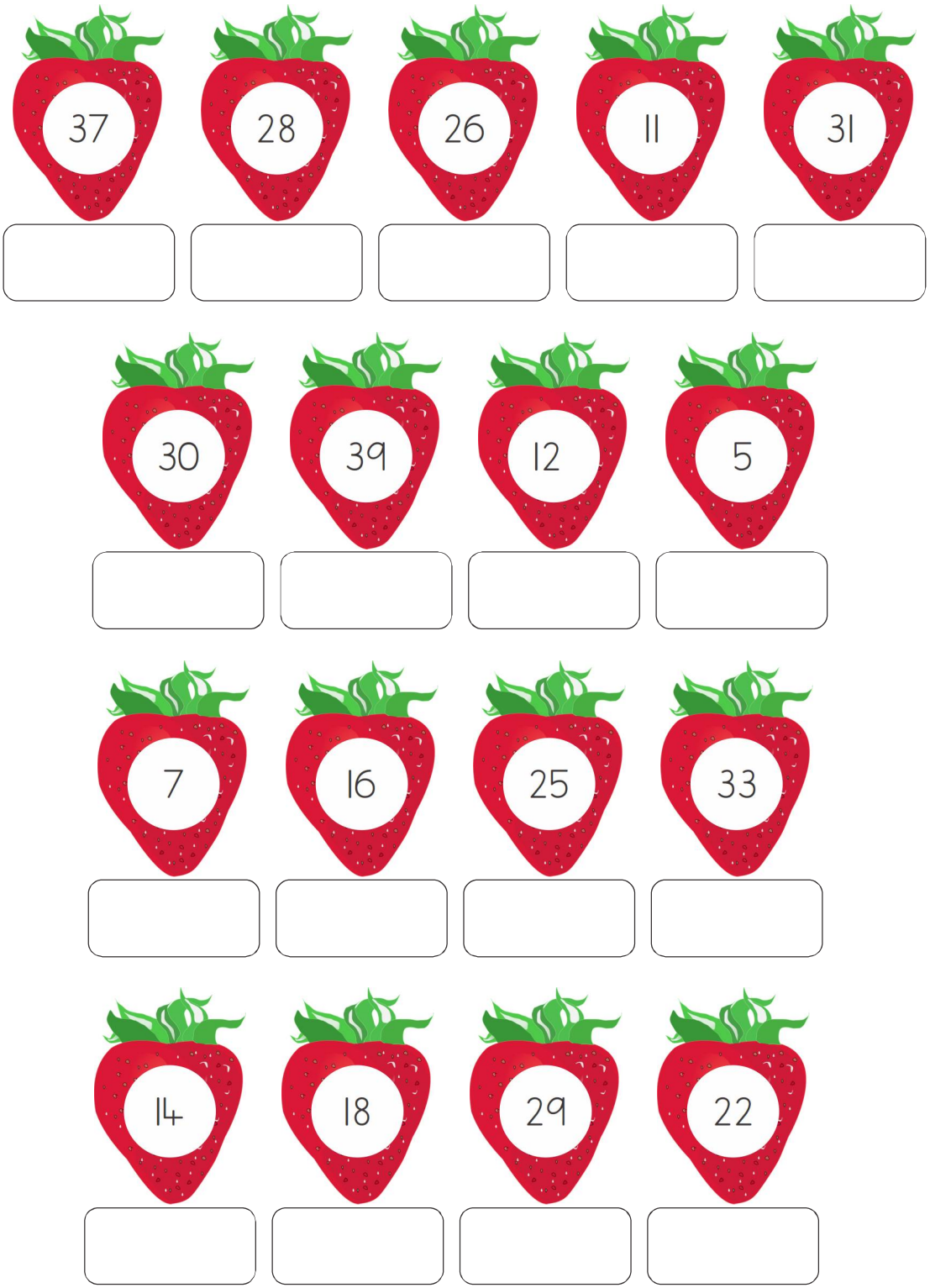

Write odd or even in the boxes below:

First Step Series
www.bookline.pk

Book Title: Math 5+

Topic: Even and Odd

Worksheet # 4

scan QR code for more worksheets

Student Name:_____ Date:_____

Look at the number cloud and sort out the even and odd numbers.

32 11 37 2 17 33 40 3 28 37 4 38 20 18 13 23

even	odd