First Step Series
www.bookline.pk

Book Title: Math 4+

Assessment # 4

Worksheet # 1

scan QR code for more worksheets

Student Name:_____Date:_____

This assessment include the numbers (1-30), Subtraction, Number Names.

Marks Division: Oral counting + Number Identification (1-50): 5 marks

Written: 45 marks

Oral Counting	Q1	Q2	Q3	Q4	Q5	Q6	Q7	Q8	Total
/5	/10	/5	/5	/5	/5	/5	/5	/5	/50

Q1. Write the counting 1 - 30. /10

T	O

T	O

T	O

Book Title: Math 4+

Worksheet # 2

scan QR code for more worksheets

Q2. Match the number with its number name. /5

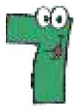	eight
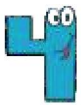	three
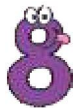	seven
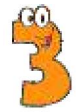	nine
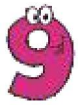	four

Q3. Read the number. Count and circle the objects according to the number. /5

27	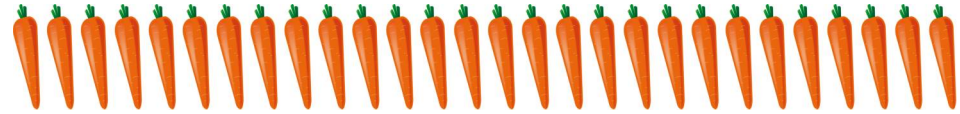
23	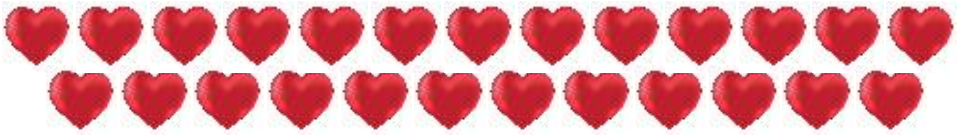
18	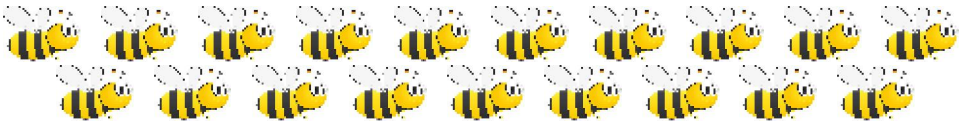
26	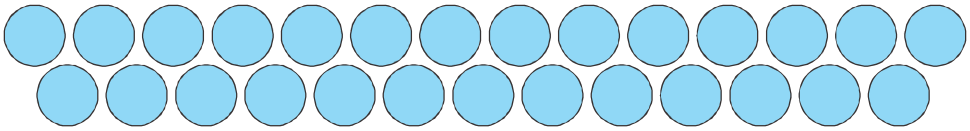
29	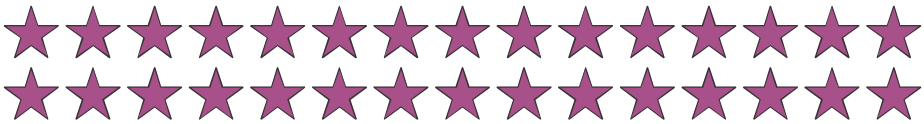

First Step Series
www.bookline.pk

Book Title: Math 4+

Worksheet # 3

scan QR code for more worksheets

Q4. Subtract the given number by crossing out the objects. /5

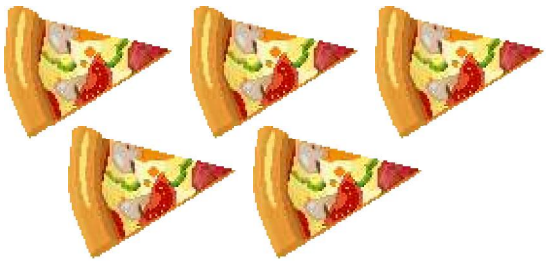

5 - 3 = ☐

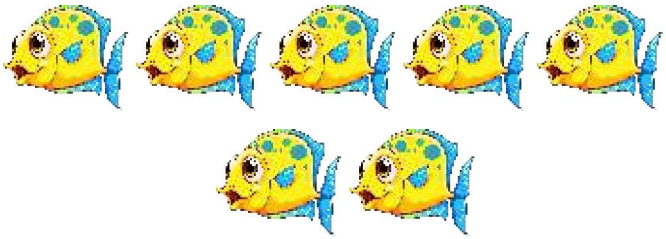

7 - 4 = ☐

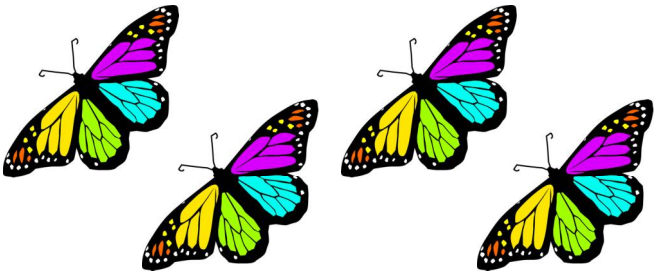

4 - 3 = ☐

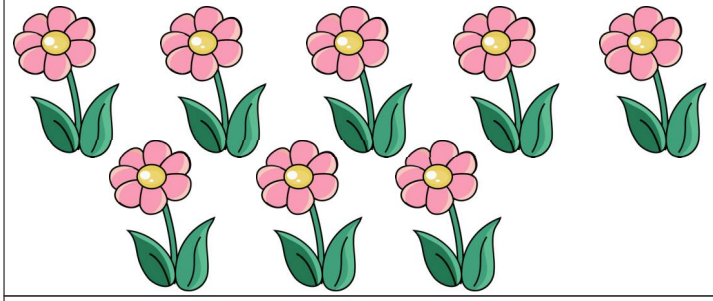

8 - 2 = ☐

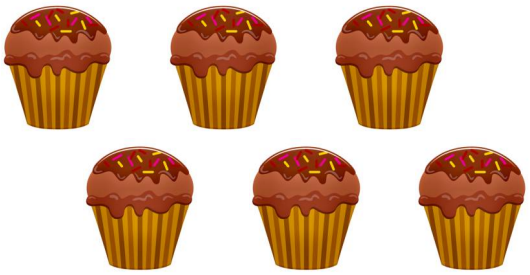

6 - 6 = ☐

Book Title: Math 4+

Worksheet # 4

scan QR code for more worksheets

Q5. Arrange the spellings and write the number names of given number. /5

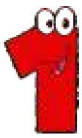

n
o e

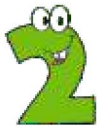

w
o t

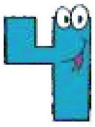

or
uf

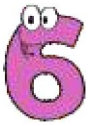

x
i s

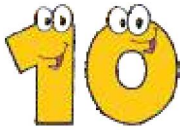

t
e n

Q6. Circle the correct number. /5

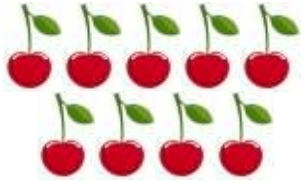

10 9 8

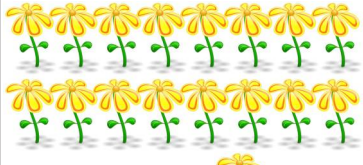

15 16 17

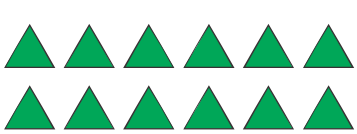

14 10 12

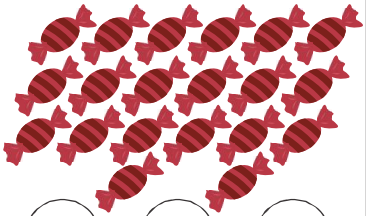

20 21 22

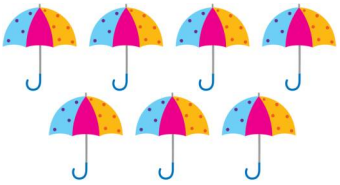

6 7 8

Book Title: Math 4+

Worksheet # 5

scan QR code for more worksheets

Q7.

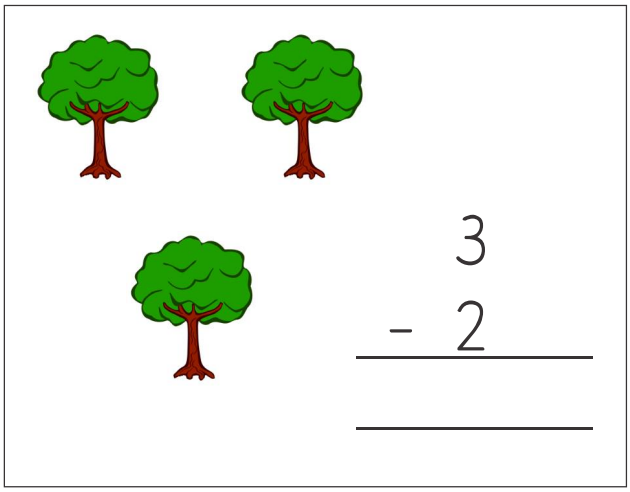

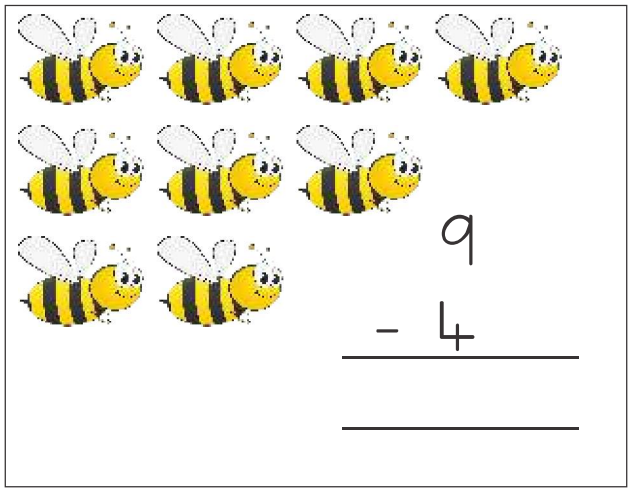

Solve the questions. /5

Q8. Write the missing number. /5

1	2	3	4	5	
7	8	9		11	
13	14			17	18
		21	22	23	
25	26		28		30