First Step Series
www.bookline.pk

Book Title: Math 5+

Topic: Number 49

Worksheet # 1

scan QR code for more worksheets

Student Name:_____ Date:_____

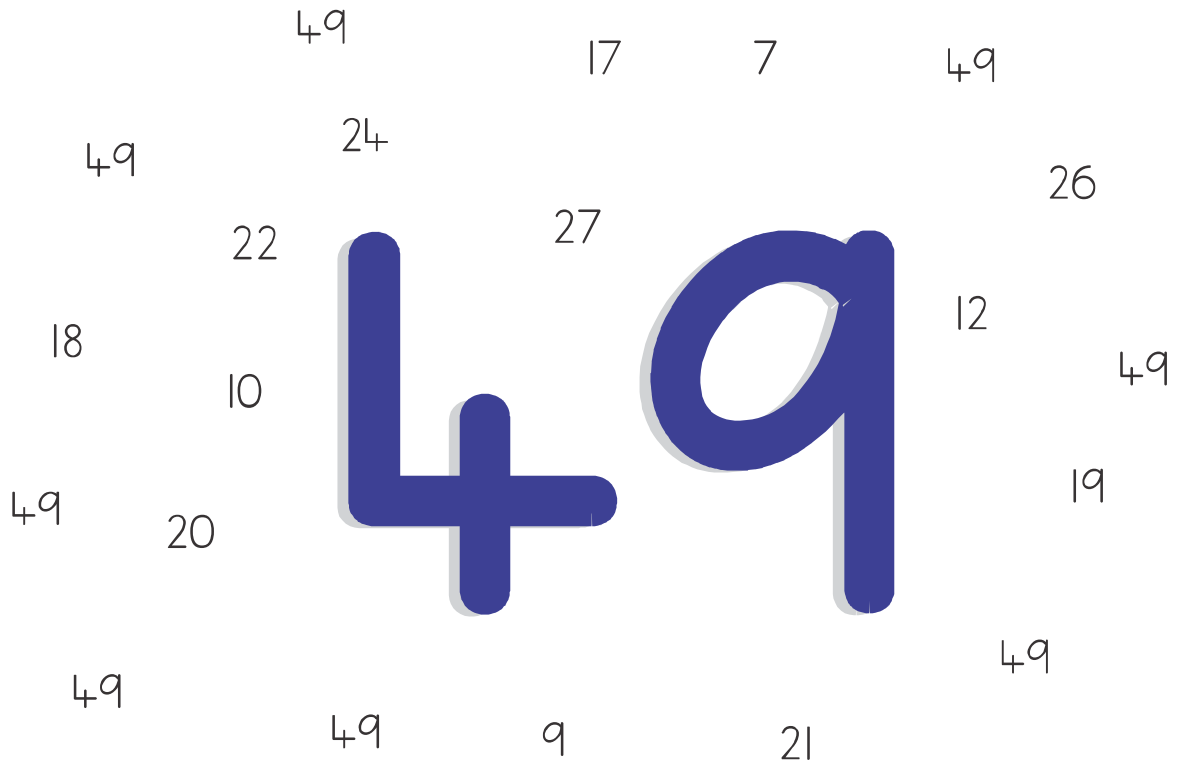

Find and circle the number '49'.

Write the number '49'.

49

First Step Series
www.bookline.pk

Book Title: Math 5+

Topic: Number 49

Worksheet # 2

scan QR code for more worksheets

Student Name:_____ Date:_____

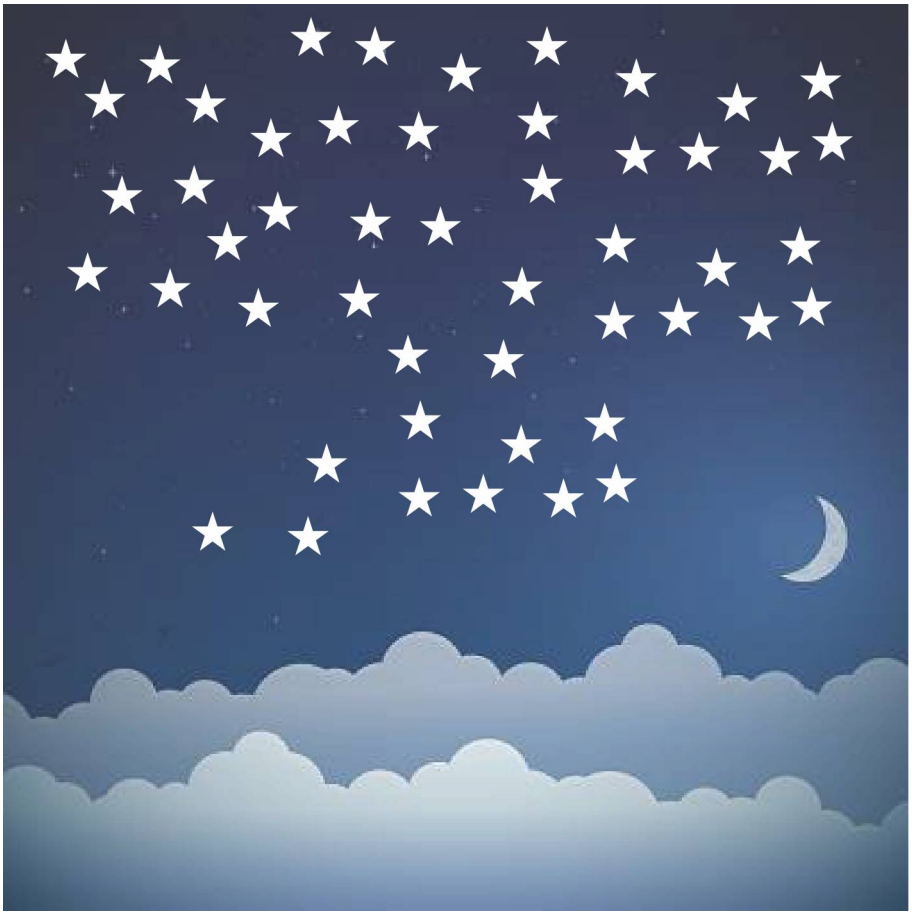

Count the stars shining in the sky and draw a line around the 49 stars.

49

Write the number '49'.

49

First Step Series
www.bookline.pk

Book Title: Math 5+

Topic: Number 49

Worksheet # 3

scan QR code for more worksheets

Student Name:_____ Date:_____

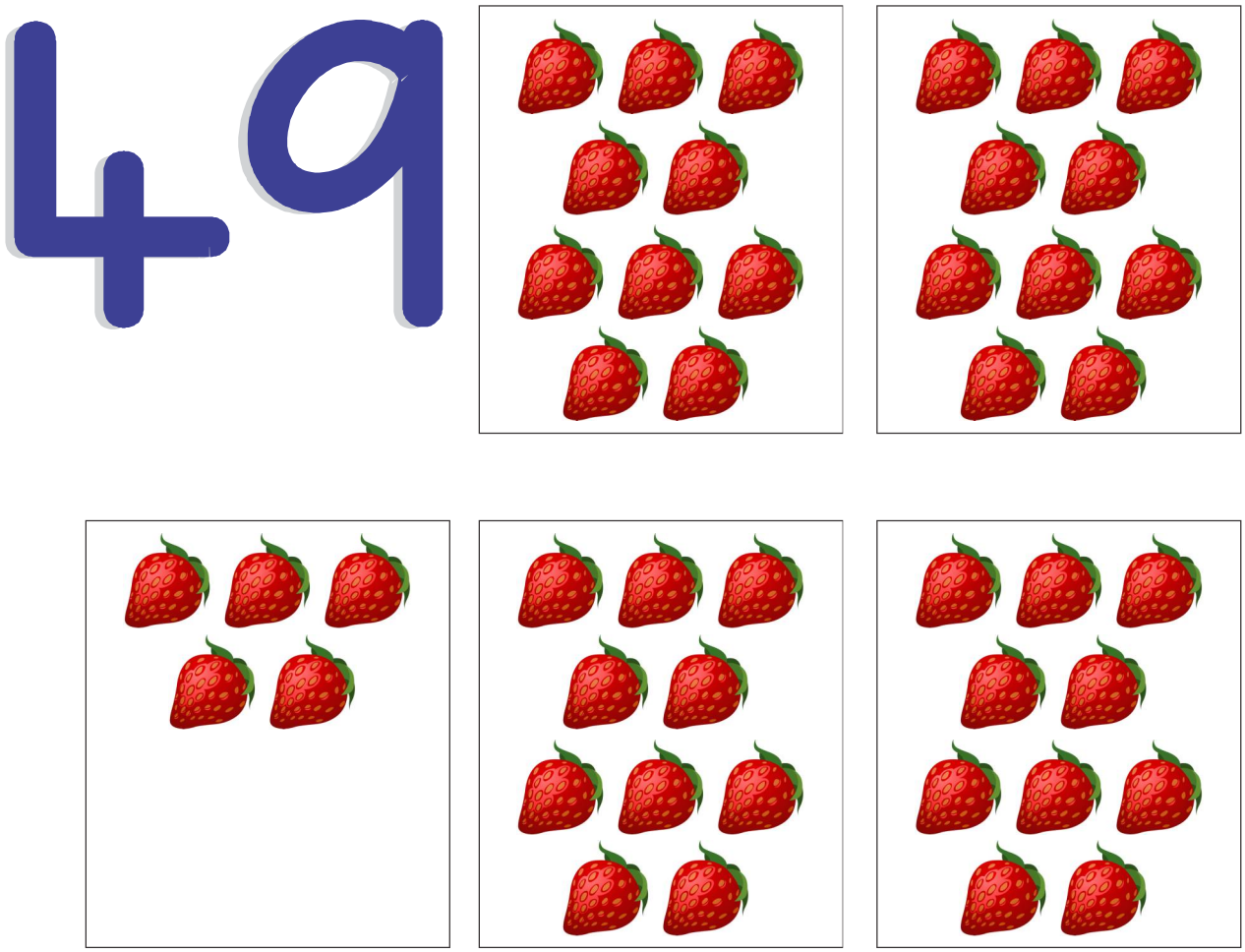

Draw more strawberries to make it number '49'.

Write the number '49'.

49

First Step Series
www.bookline.pk

Book Title: Math 5+

Topic: Number 49

Worksheet # 4

scan QR code for more worksheets

Student Name:_____ Date:_____

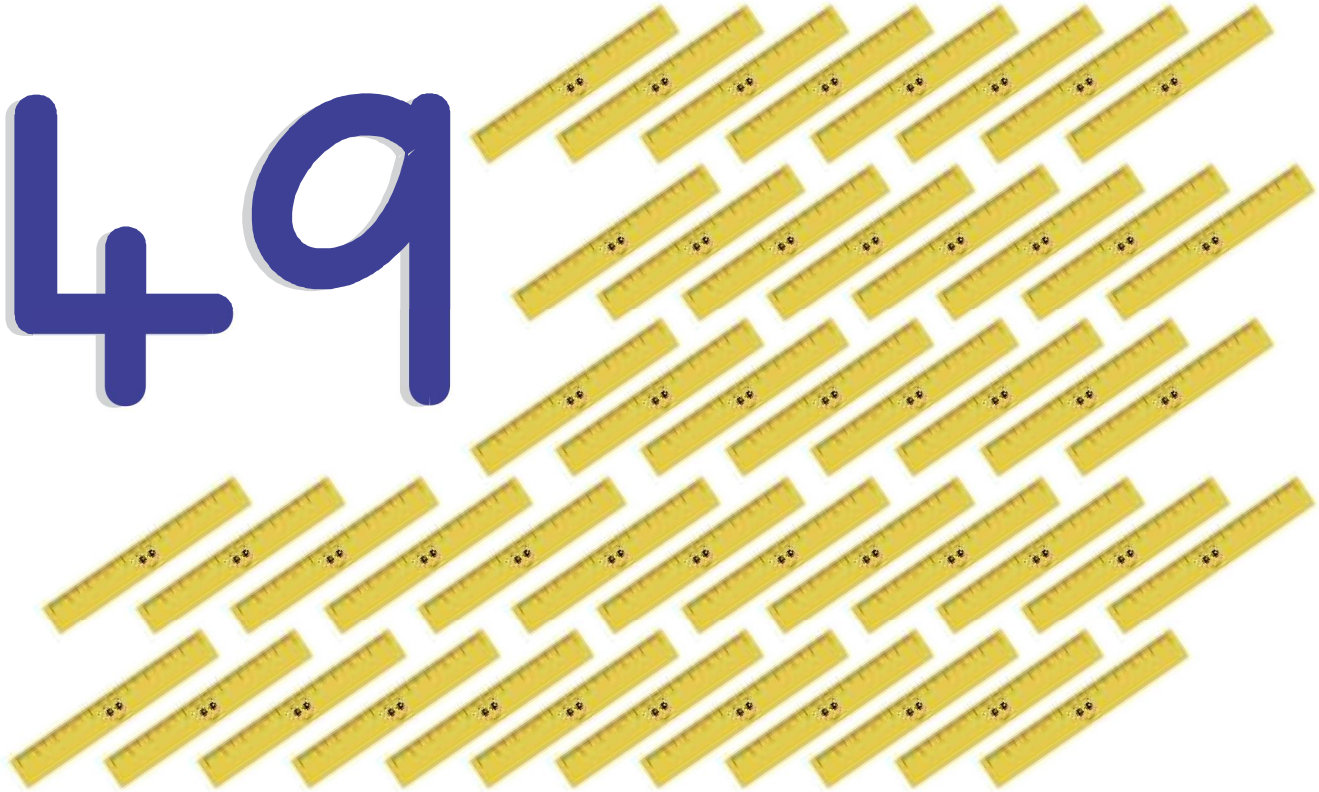

Count the scale and write the number '49'.