First Step Series
www.bookline.pk

Book Title: Math 5+

Topic: Revision 41 - 45

Worksheet # 1

scan QR code for more worksheets

Student Name:_____ Date:_____

Count the objects and write the number in the given box.

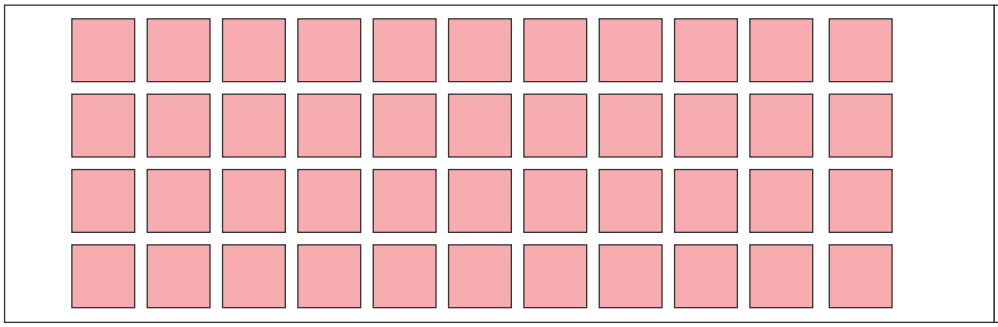

_____

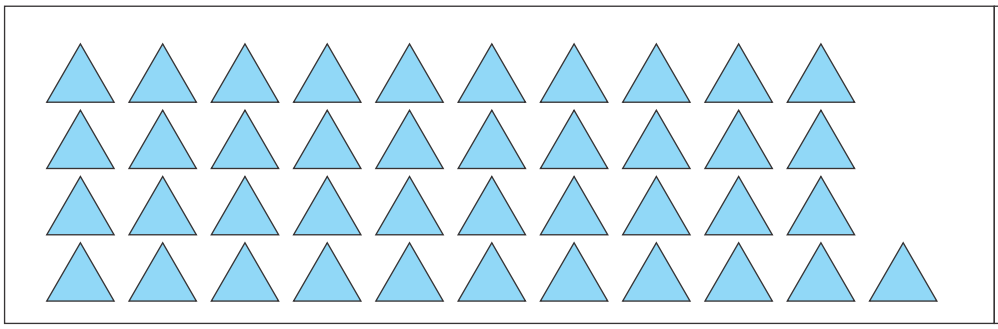

_____

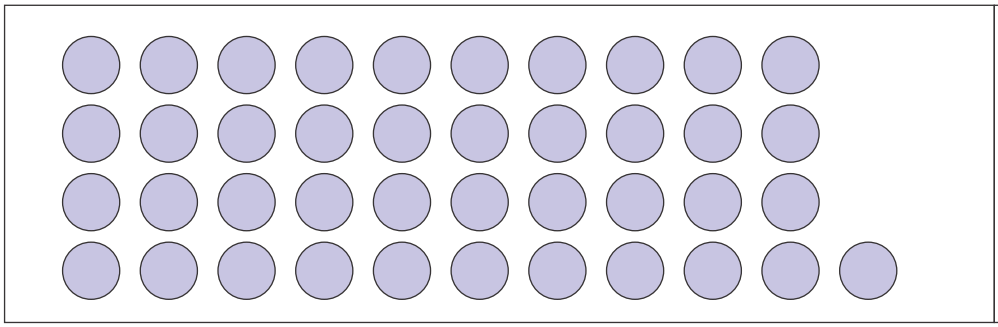

_____

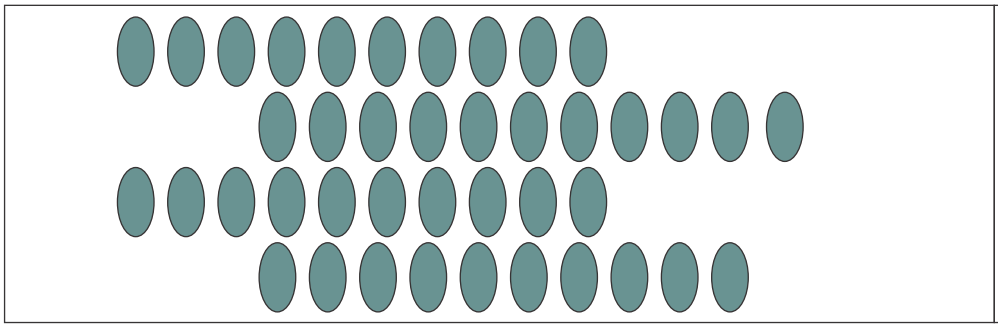

_____

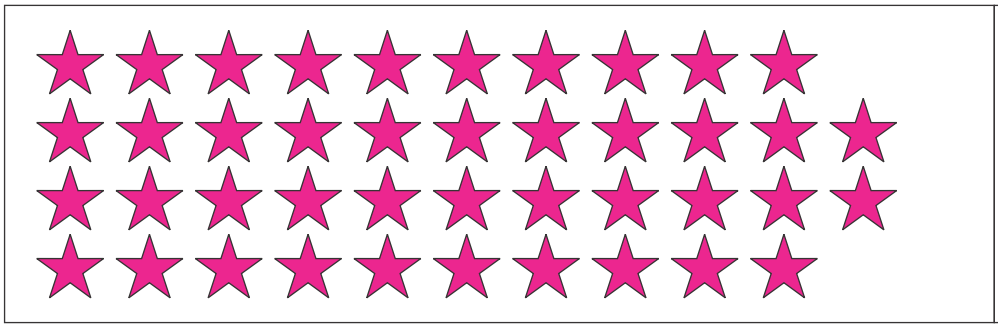

_____

First Step Series
www.bookline.pk

Book Title: Math 5+

Topic: Revision 41 - 45

Worksheet # 2

scan QR code for more worksheets

Student Name:_____ Date:_____

Write the missing numbers.

	45	41	
42		44	
			43
44		40	
43		45	

First Step Series
www.bookline.pk

Book Title: Math 5+

Topic: Revision (41 - 45)

Worksheet # 3

scan QR code for more worksheets

Student Name:_____ Date:_____

Split and write the number into tens and ones.

		tens	ones
43	=		
41	=		
45	=		
44	=		
42	=		

First Step Series
www.bookline.pk

Book Title: Math 5+

Topic: Revision (41 - 45)

Worksheet # 4

scan QR code for more worksheets

Student Name:_____ Date:_____

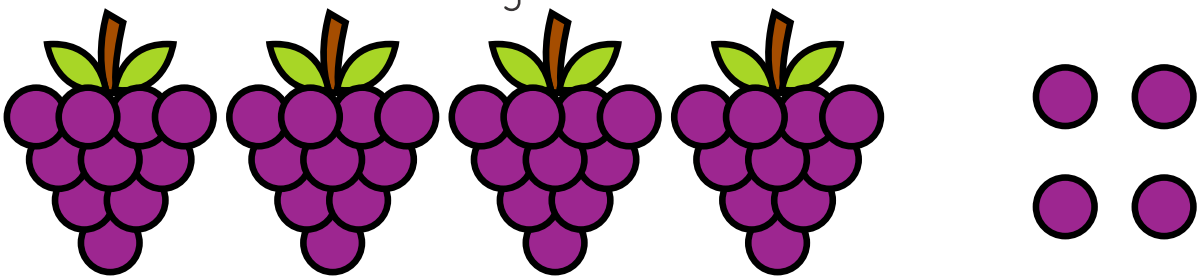

Count and write how many tens and ones.

tens	ones

= ☐

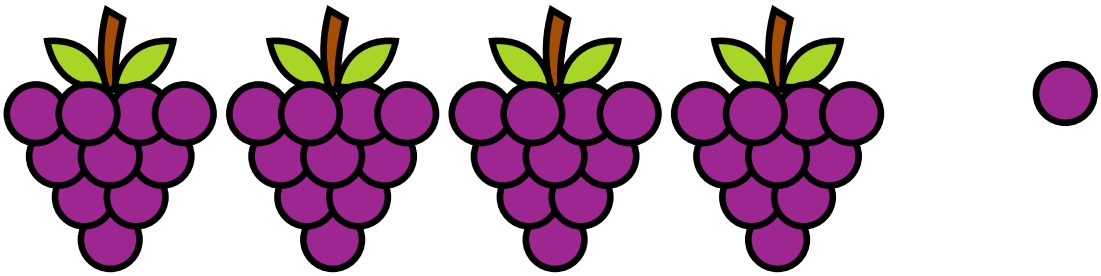

tens	ones

= ☐

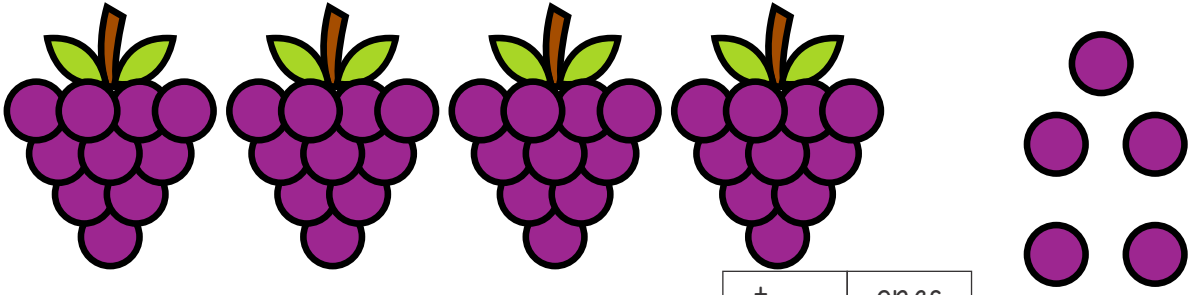

tens	ones

= ☐

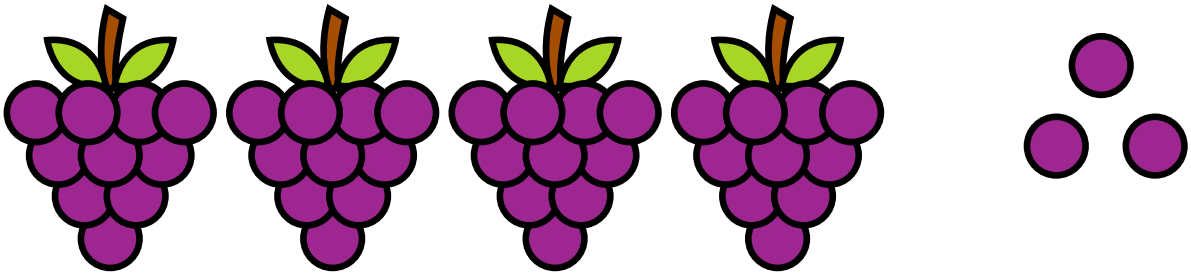

tens	ones

= ☐