First Step Series
www.bookline.pk

Book Title: Math 5+

Topic: Number 45

Worksheet # 1

scan QR code for more worksheets

Student Name:_____Date:_____

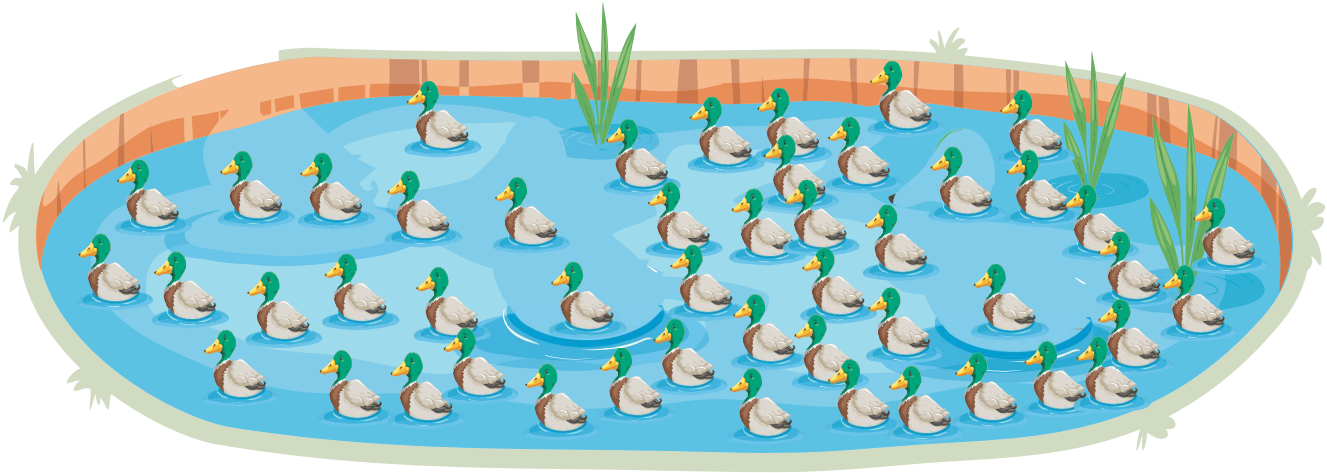

Count the ducks and draw a line around te '45' ducks swimming in the pond.

45

Write the number '45'.

45

First Step Series
www.bookline.pk

Book Title: Math 5+

Topic: Number 45

Worksheet # 2

scan QR code for more worksheets

Student Name:_____Date:_____

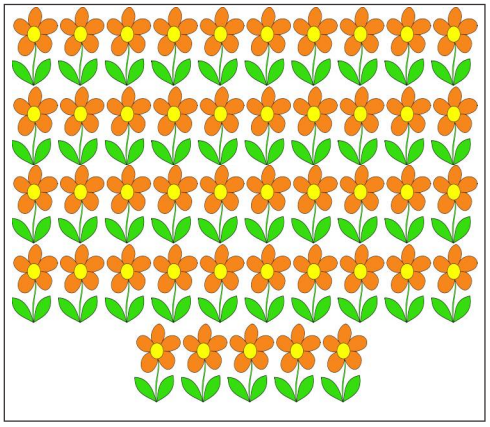

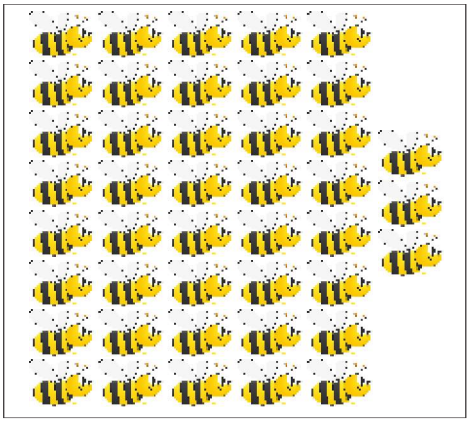

Count and match the set of '45' thing with number '45'.

45

Write the number '45'.

45

First Step Series
www.bookline.pk

Book Title: Math 5+

Topic: Number 45

Worksheet # 3

scan QR code for more worksheets

Student Name:_____ Date:_____

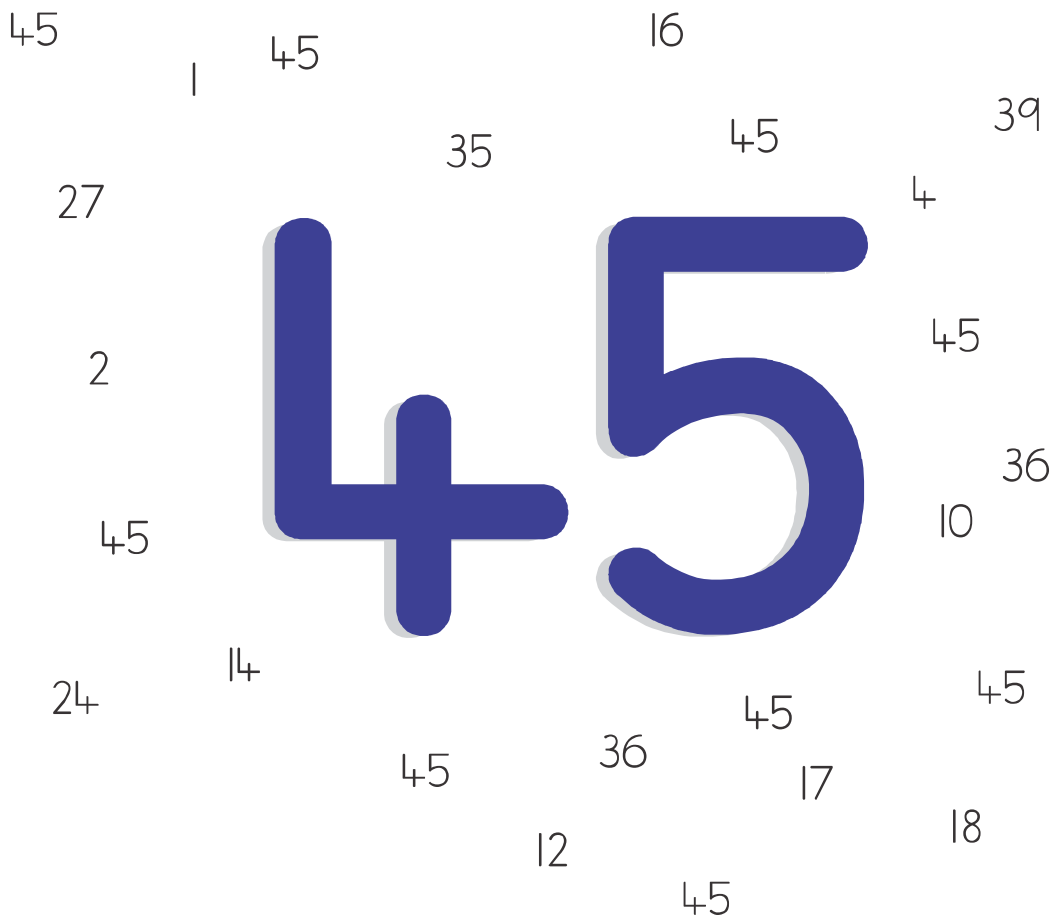

Find and circle the number '45.

Write the number '45'.

45

First Step Series
www.bookline.pk

Book Title: Math 5+

Topic: Number 44

Worksheet # 4

scan QR code for more worksheets

Student Name:_____Date:_____

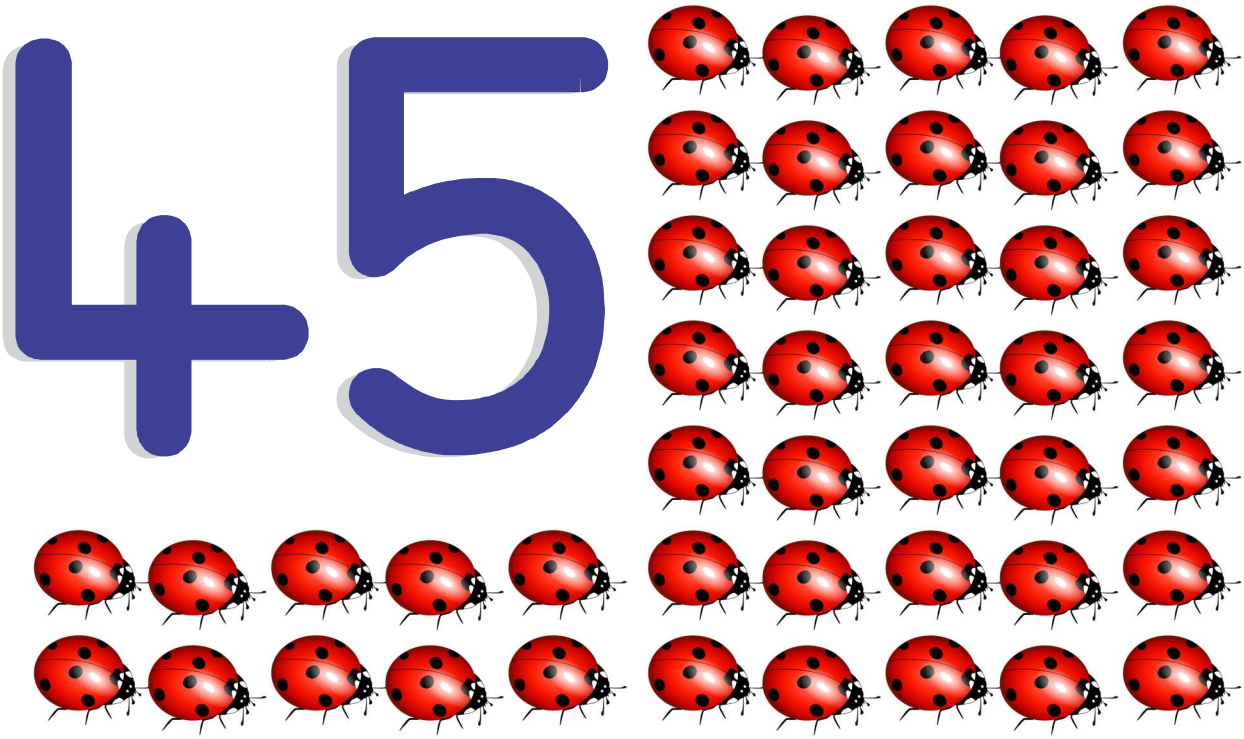

Count the ladybirds and write the number '45'.