First Step Series
www.bookline.pk

Book Title: Math 4+

Topic: Revision (11 - 30)

Worksheet # 1

scan QR code for more worksheets

Student Name:_____ Date:_____

Count and match the numbers.

15

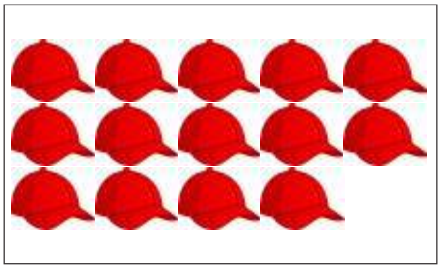

11

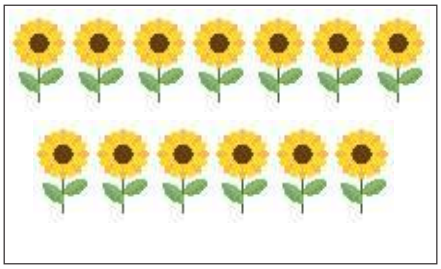

12

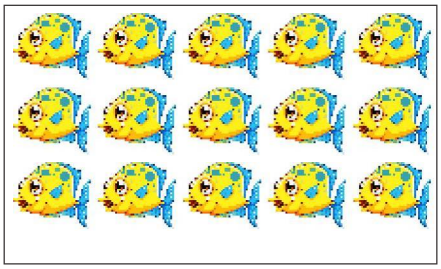

14

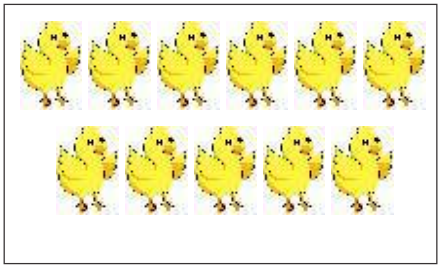

13

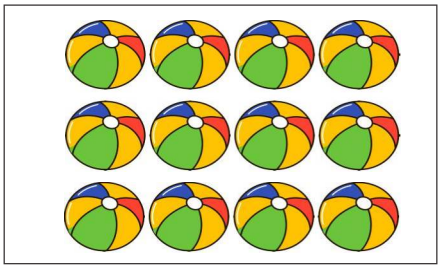

First Step Series
www.bookline.pk

Book Title: Math 4+

Topic: Revision (11 - 30)

Worksheet # 2

scan QR code for more worksheets

Student Name:_____ Date:_____

Read the number and circle the picture accordingly.

20	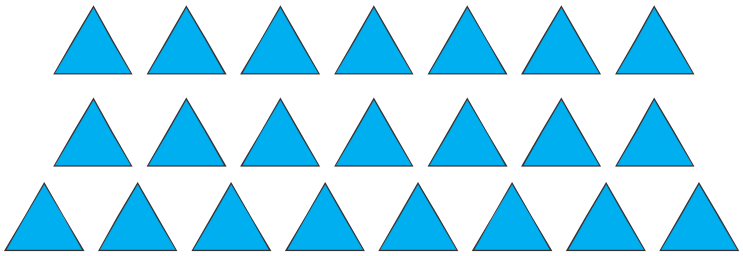
18	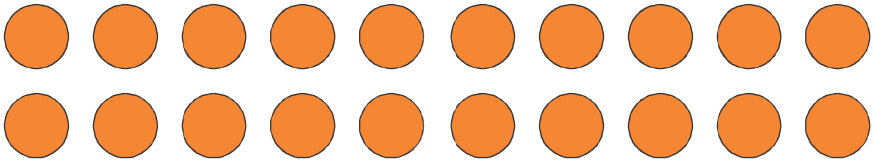
17	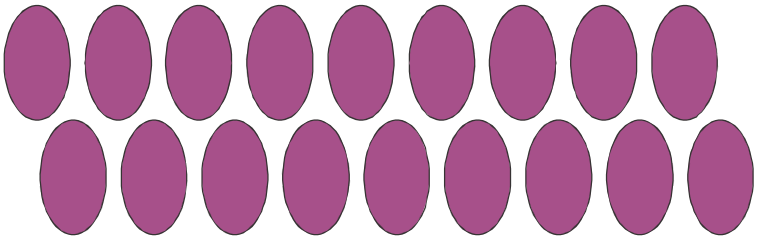
19	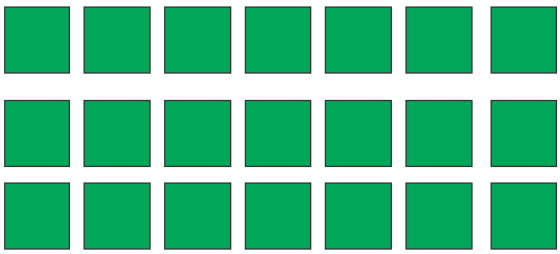
16	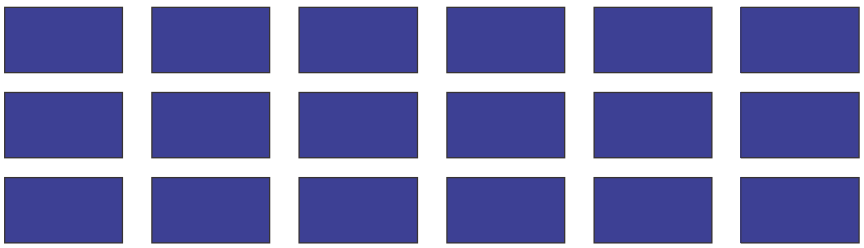

First Step Series
www.bookline.pk

Book Title: Math 4+

Topic: Revision (11 - 30)

Worksheet # 3

scan QR code for more worksheets

Student Name:_____ Date:_____

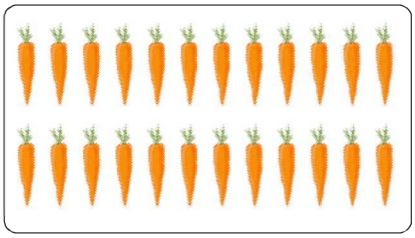

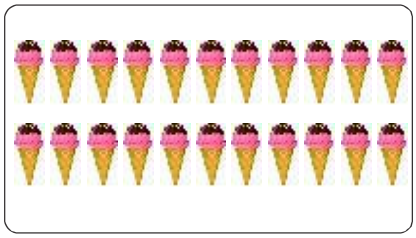

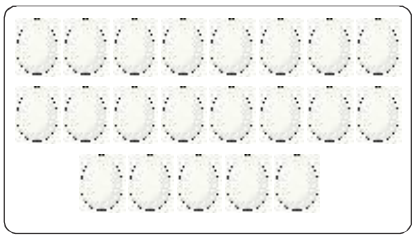

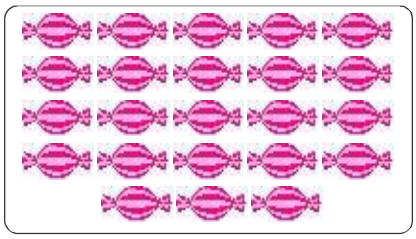

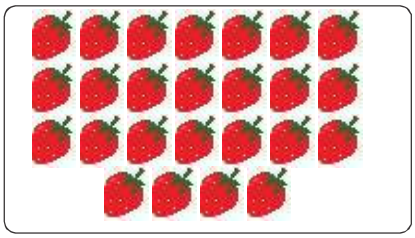

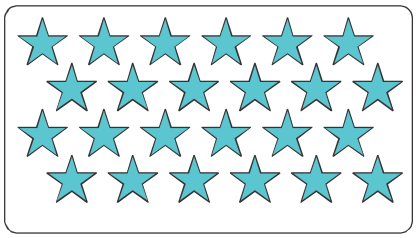

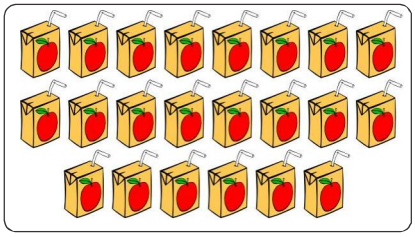

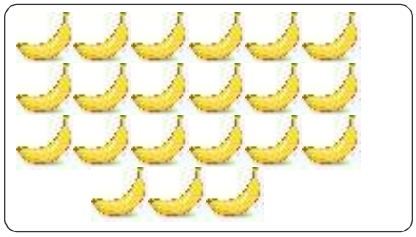

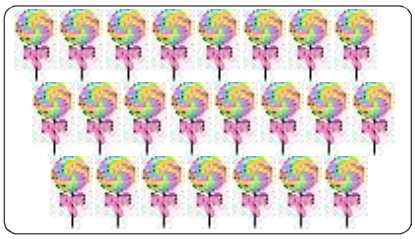

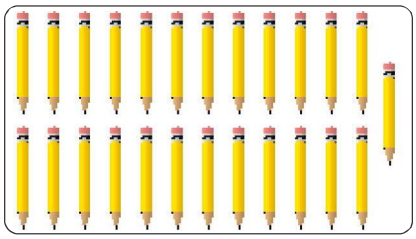

Count and join the groups which have equal number of pictures.

First Step Series
www.bookline.pk

Book Title: Math 4+

Topic: Revision (11 - 30)

Worksheet # 4

scan QR code for more worksheets

Student Name:_____Date:_____

Read the number count and circle the object according to the number.

28	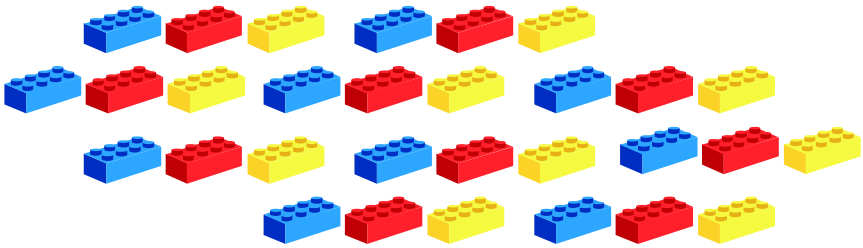
29	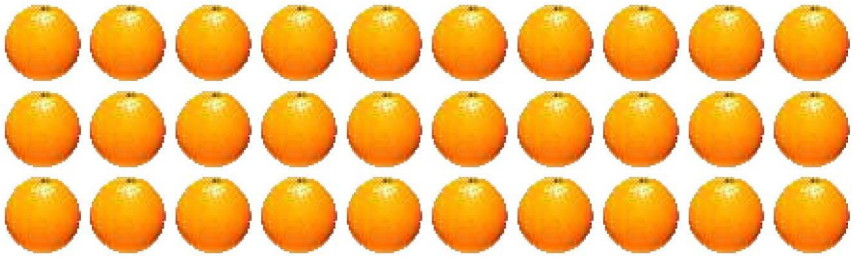
26	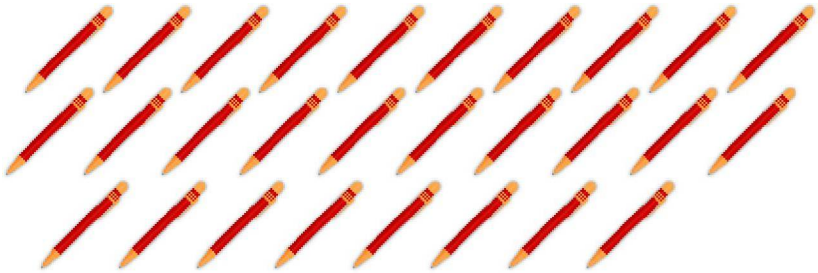
30	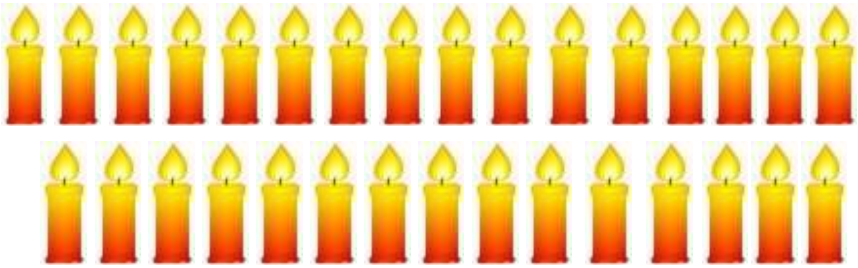
27	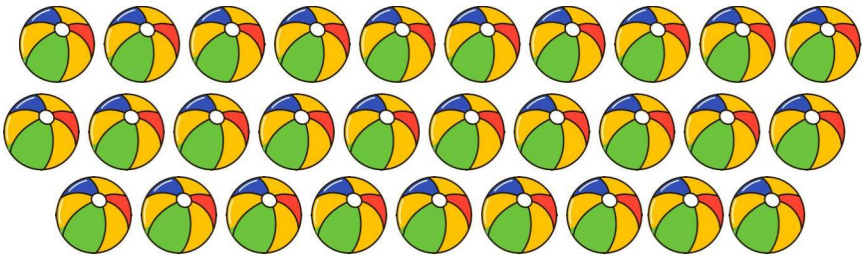

First Step Series
www.bookline.pk

Book Title: Math 4+

Topic: Revision (11 - 30)

Worksheet # 5

scan QR code for more worksheets

Student Name:_____ Date:_____

Count and colour the correct number.

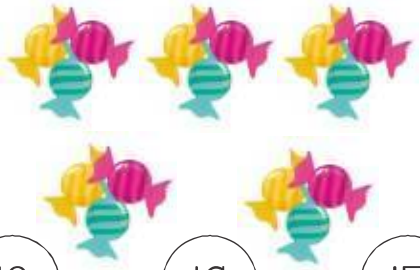

12 19 15

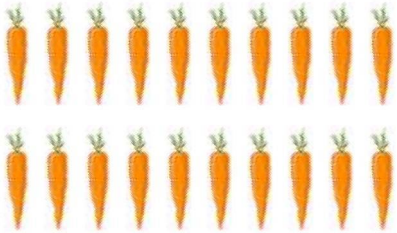

20 11 14

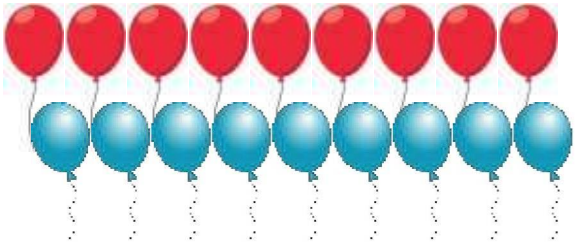

17 18 16

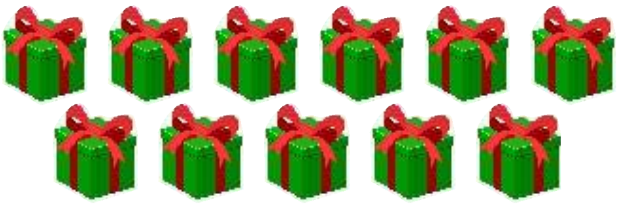

15 10 11

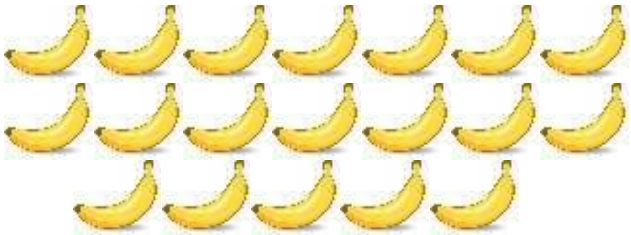

19 20 18

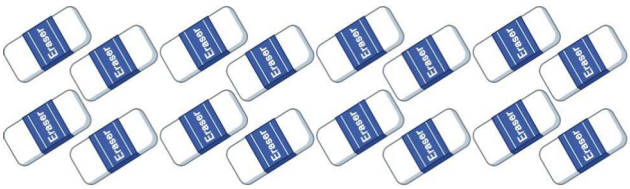

15 16 14

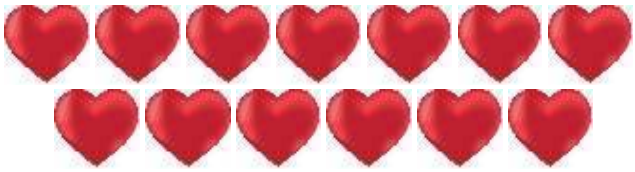

12 13 17

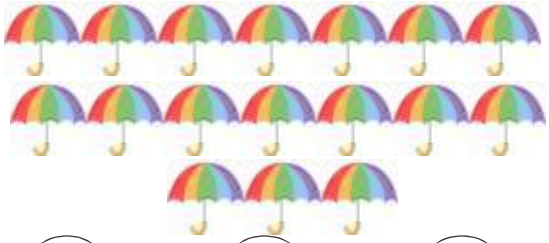

19 18 17

First Step Series
www.bookline.pk

Book Title: Math 4+

Topic: Revision (11 - 30)

Worksheet # 6

scan QR code for more worksheets

Student Name:_____ Date:_____

Read the number and stamp the colour dots with the finger.

22	
26	
28	
21	
24	
30	
27	

First Step Series
www.bookline.pk

Book Title: Math 4+

Topic: Revision (11 - 30)

Worksheet # 7

scan QR code for more worksheets

Student Name:_____ Date:_____

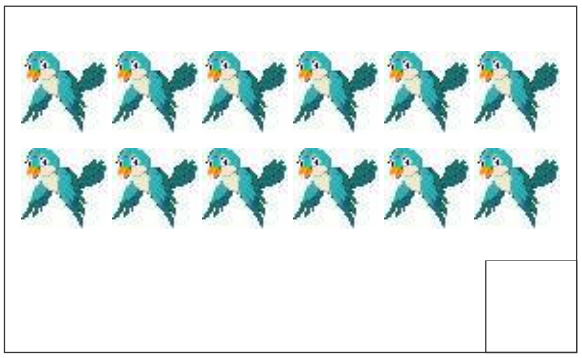

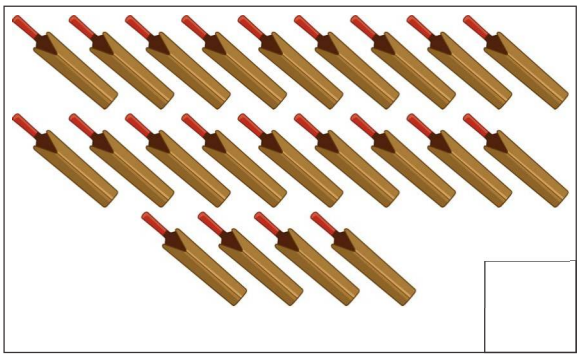

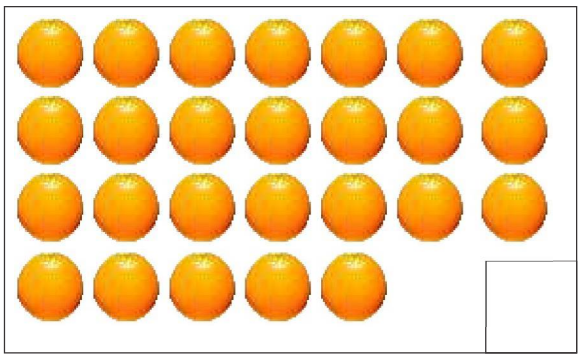

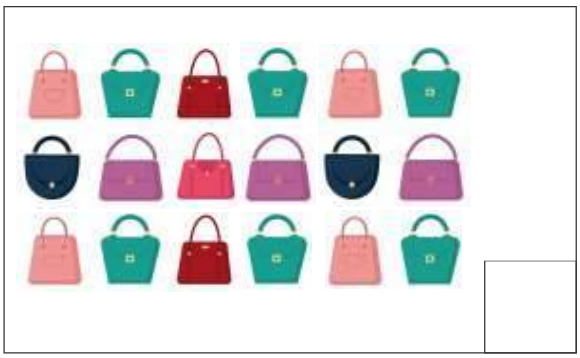

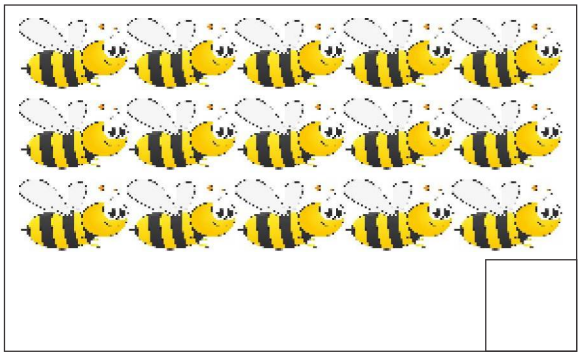

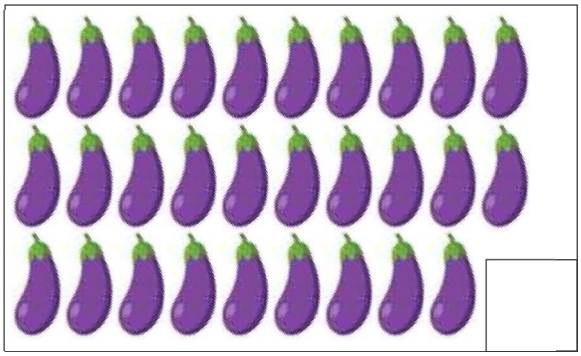

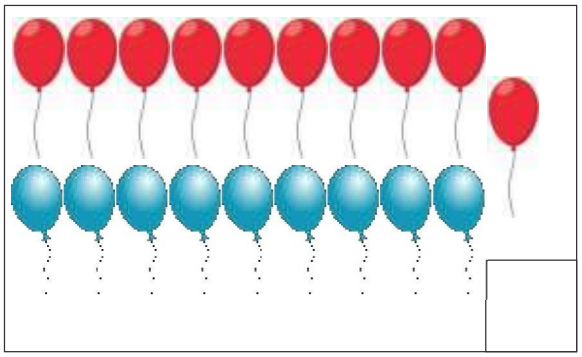

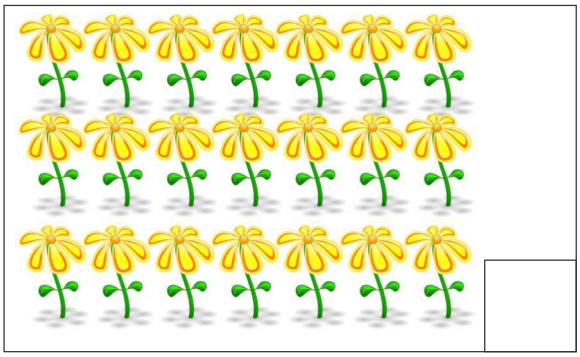

Count the pictures and write the correct answer in the given box.

First Step Series
www.bookline.pk

Book Title: Math 4+

Topic: Revision (11 - 30)

Worksheet # 8

scan QR code for more worksheets

Student Name:_____ Date:_____

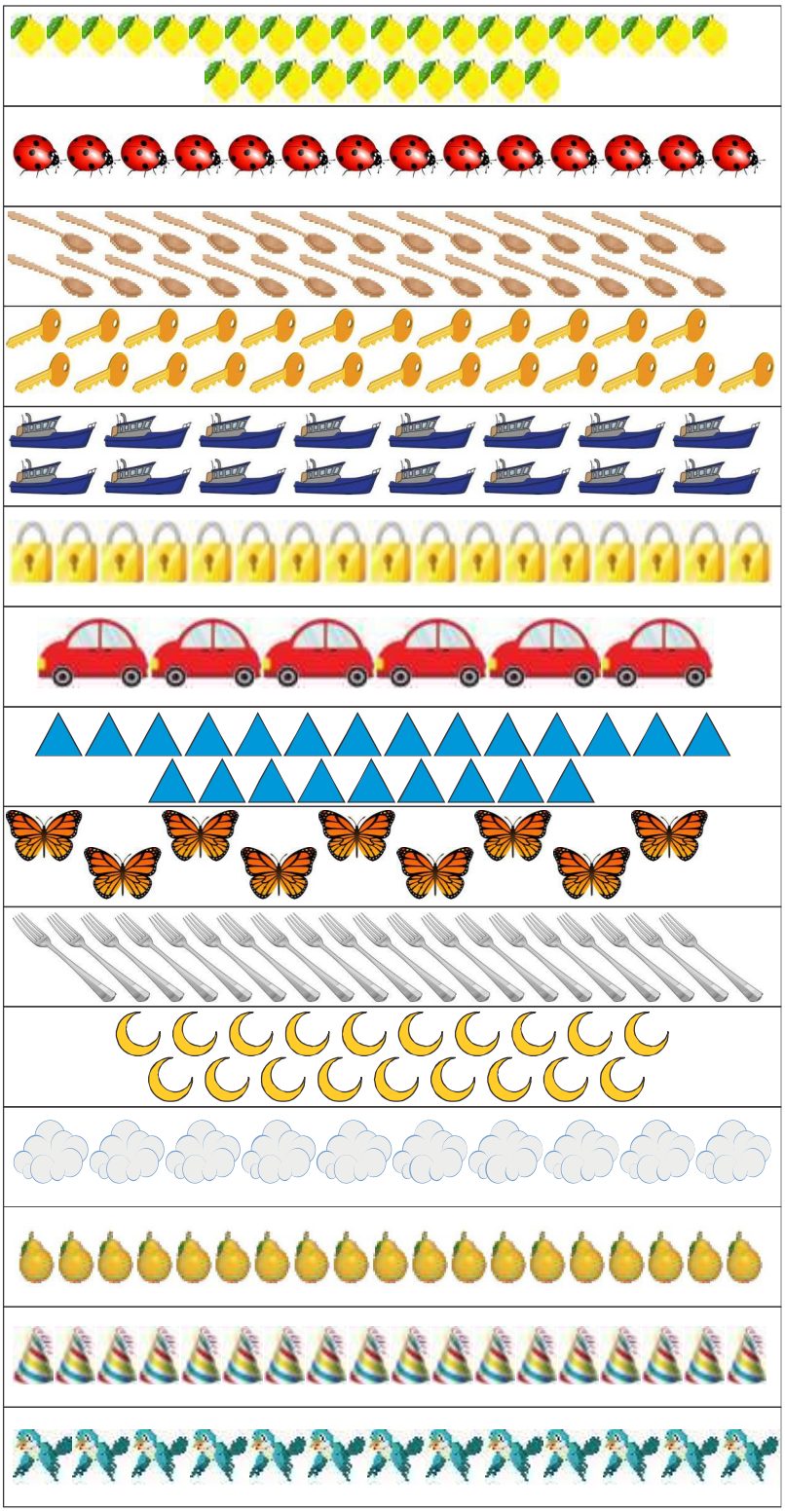

Count the group of things and match them with correct number: 1 - 30

6
25
18
10
20
9
13
21
30
17
14
23
19
28
16

First Step Series
www.bookline.pk

Book Title: Math 4+

Topic: Revision (1 - 30)

Worksheet # 9

scan QR code for more worksheets

Student Name:_____ Date:_____

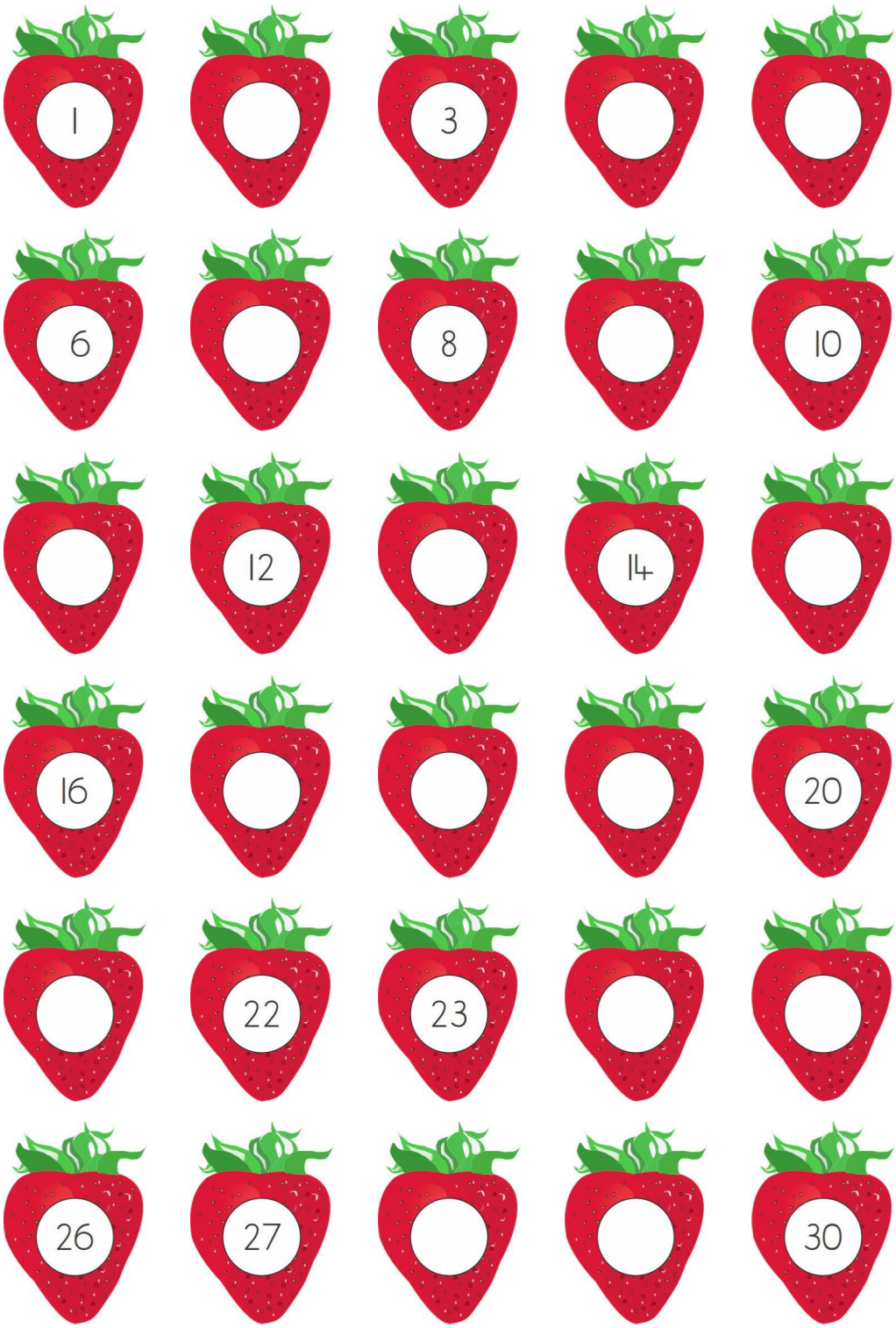

Write the missing number 1 - 30.

First Step Series
www.bookline.pk

Book Title: Math 4+

Topic: Revision (1 - 30)

Worksheet # 10

scan QR code for more worksheets

Student Name:_____ Date:_____

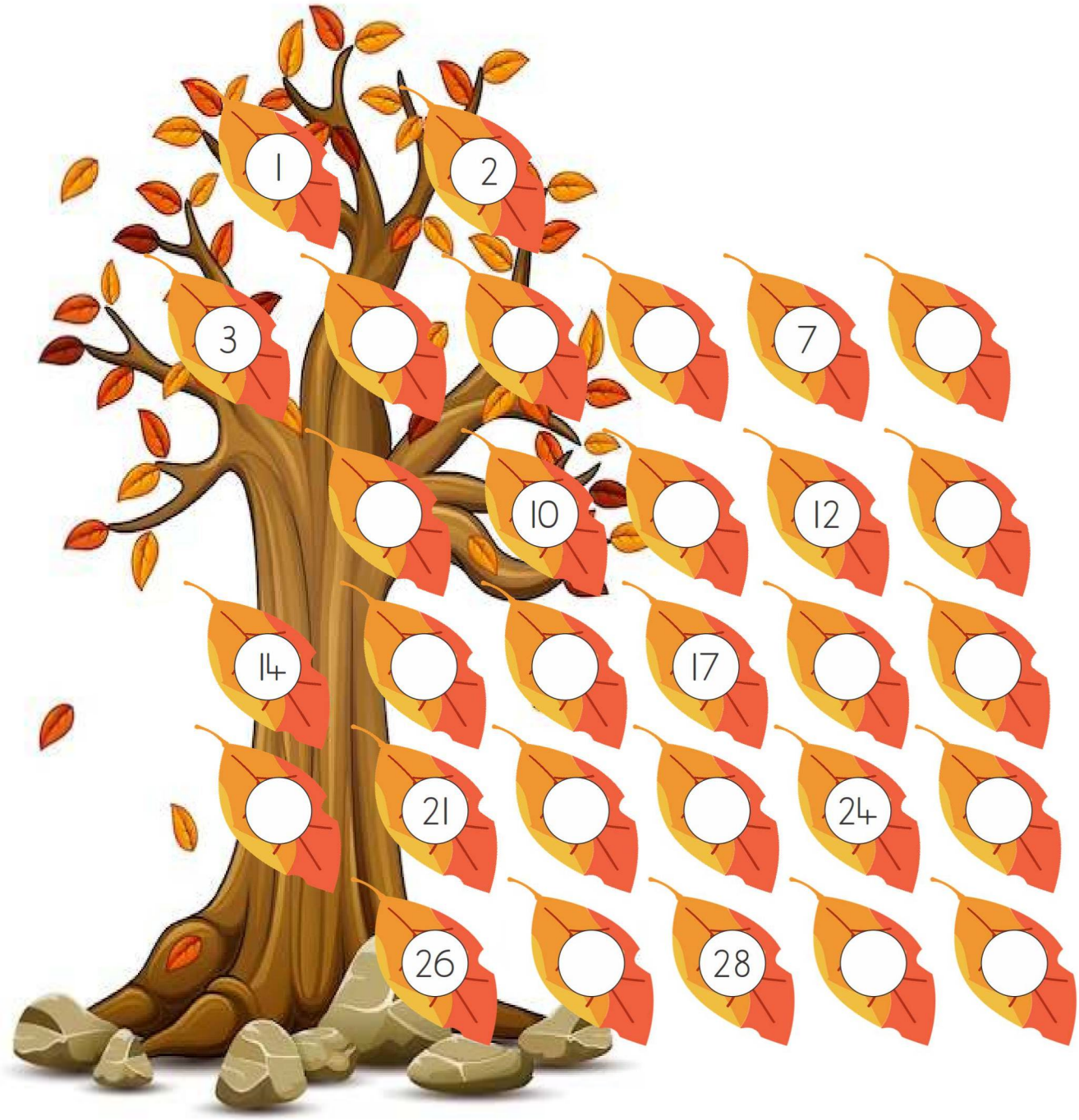

Write the missing numbers in falling leaves (1 - 30).