First Step Series
www.bookline.pk

Book Title: Math 5+

Topic: Tense and Ones

Worksheet # 1

scan QR code for more worksheets

Student Name:_____ Date:_____

Count and write the correct number of tens and ones in the blanks.

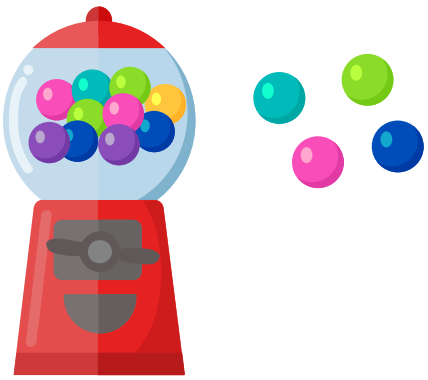

tens	ones

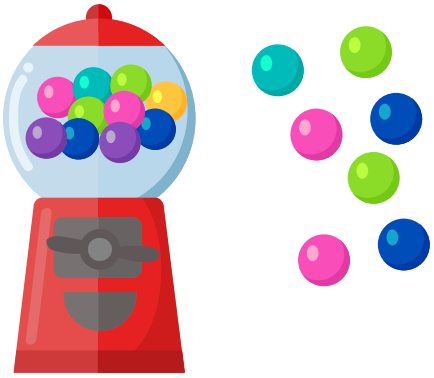

tens	ones

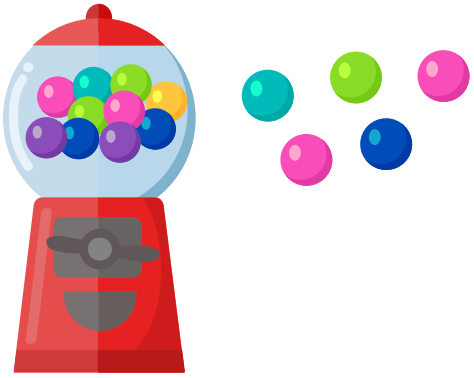

tens	ones

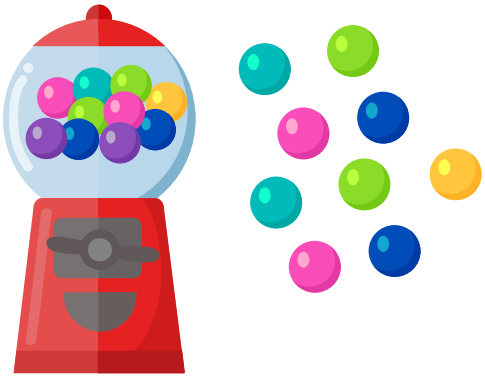

tens	ones

First Step Series
www.bookline.pk

Book Title: Math 5+

Topic: Tense and Ones

Worksheet # 2

scan QR code for more worksheets

Student Name:_____ Date:_____

Count and write the correct number of tens and ones.

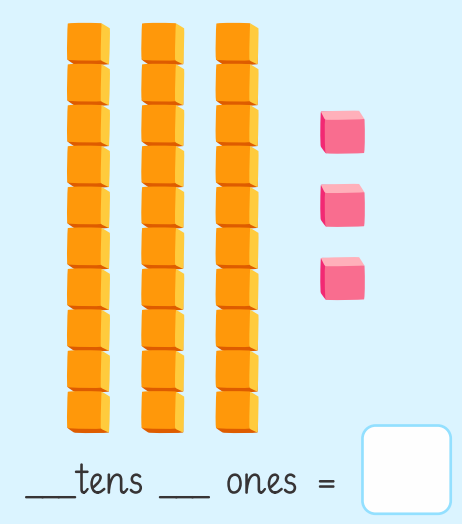

___tens ___ ones =

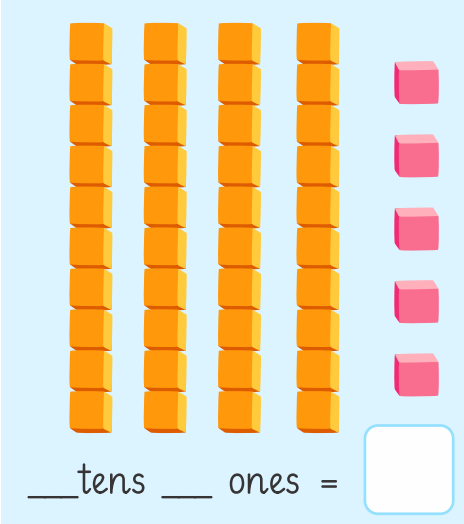

___tens ___ ones =

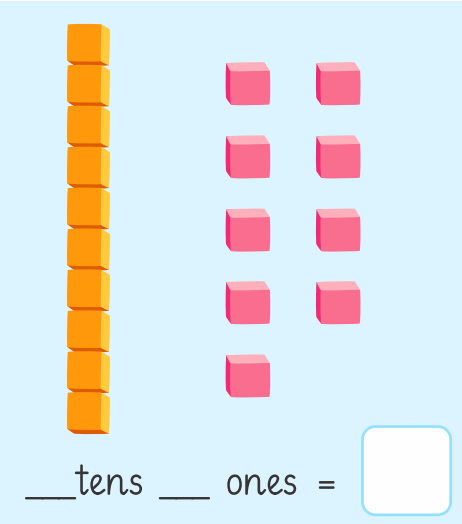

___tens ___ ones =

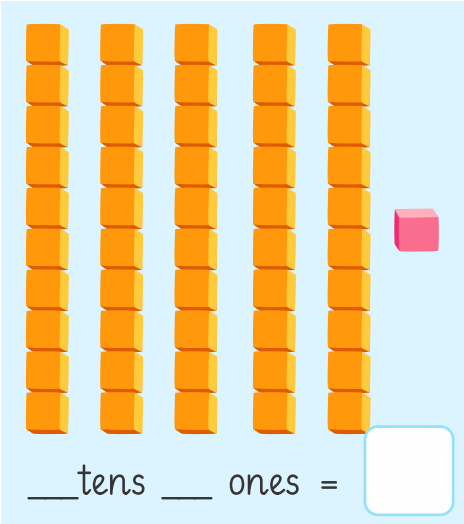

___tens ___ ones =

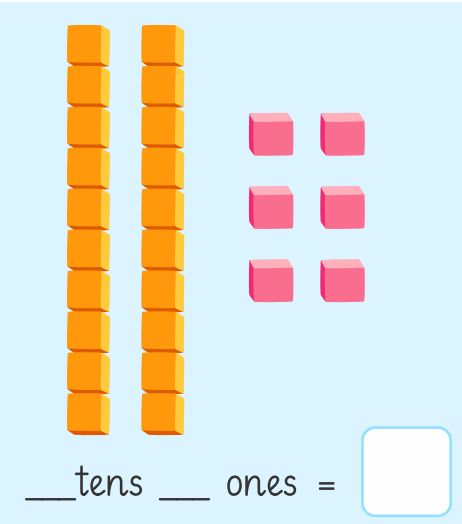

___tens ___ ones =

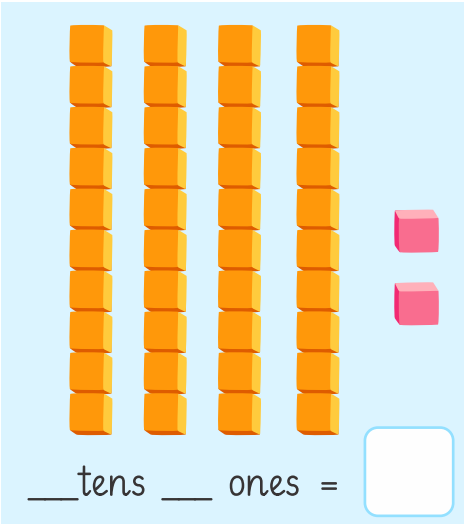

___tens ___ ones =

First Step Series
www.bookline.pk

Book Title: Math 5+

Topic: Tense and Ones

Worksheet # 3

scan QR code for more worksheets

Student Name:_____ Date:_____

Count each set of blocks using tens and ones. Write the correct answer in the given box.

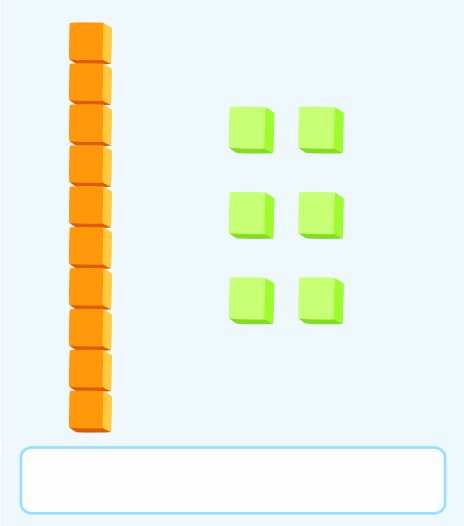

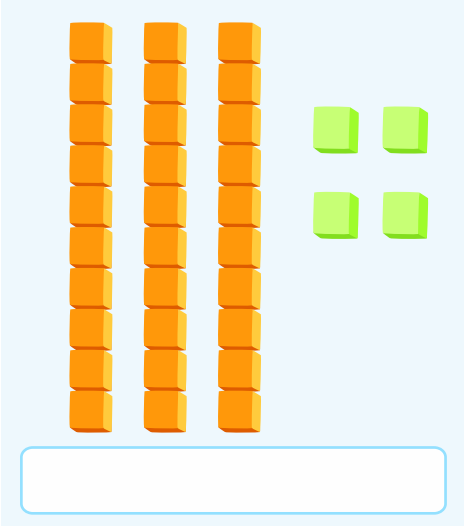

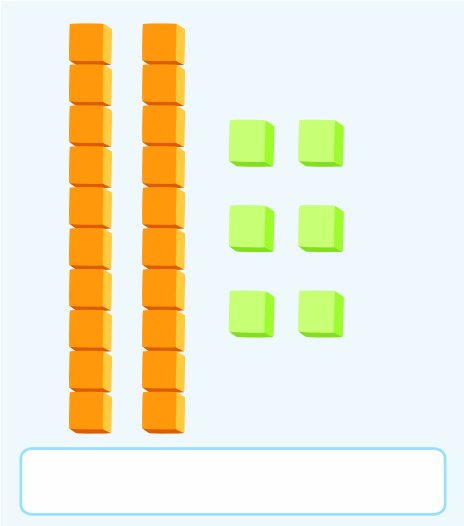

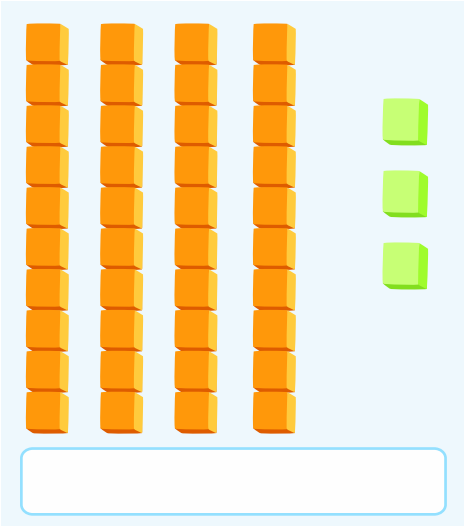

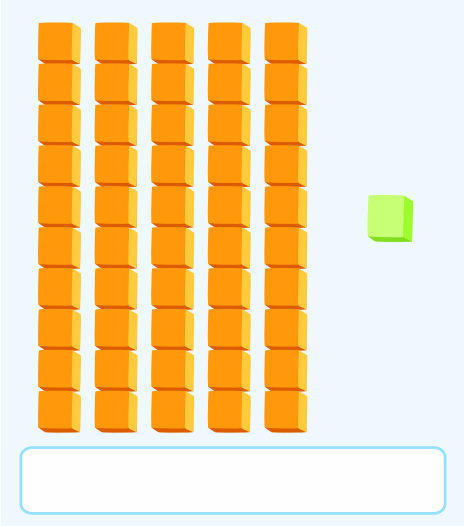

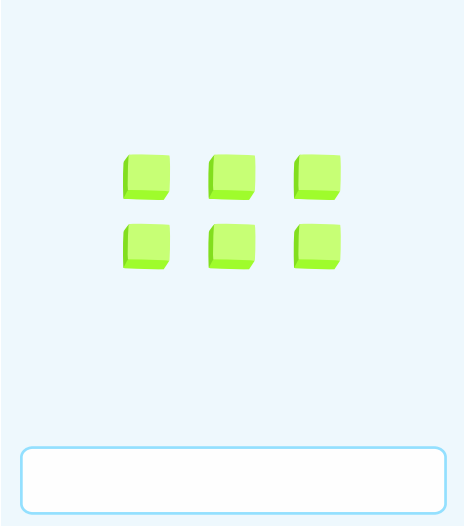

First Step Series
www.bookline.pk

Book Title: Math 5+

Topic: Tense and Ones

Worksheet # 4

scan QR code for more worksheets

Student Name:_____ Date:_____

Match the correct tens and ones with its numbers.

3 tens	7 ones	=	31
5 tens	0 ones	=	37
3 tens	1 ones	=	50
1 tens	9 ones	=	44
2 tens	4 ones	=	12
4 tens	4 ones	=	24
1 tens	2 ones	=	19

First Step Series
www.bookline.pk

Book Title: Math 5+

Topic: Tense and Ones

Worksheet # 5

scan QR code for more worksheets

Student Name:_____ Date:_____

Write these number into tens and ones.

		tens	ones
41	=		
7	=		
16	=		
27	=		
40	=		
33	=		
14	=		
45	=		

First Step Series
www.bookline.pk

Book Title: Math 5+

Topic: Tense and Ones

Worksheet # 6

scan QR code for more worksheets

Student Name:_____ Date:_____

Write the missing numbers.

3 tens	ones	=	30
2 tens	8 ones	=	
tens	ones	=	50
1 tens	3 tens	=	
0 tens	9 tens	=	
tens	ones	=	43
tens	9 tens	=	29
3 tens	ones	=	34
2 tens	1 ones	=	
4 tens	0 ones	=	